How many services of each will be in Carrick?

Is the number of services going to be HIGHER or LOWER?

How many services of each will be in Carrick?

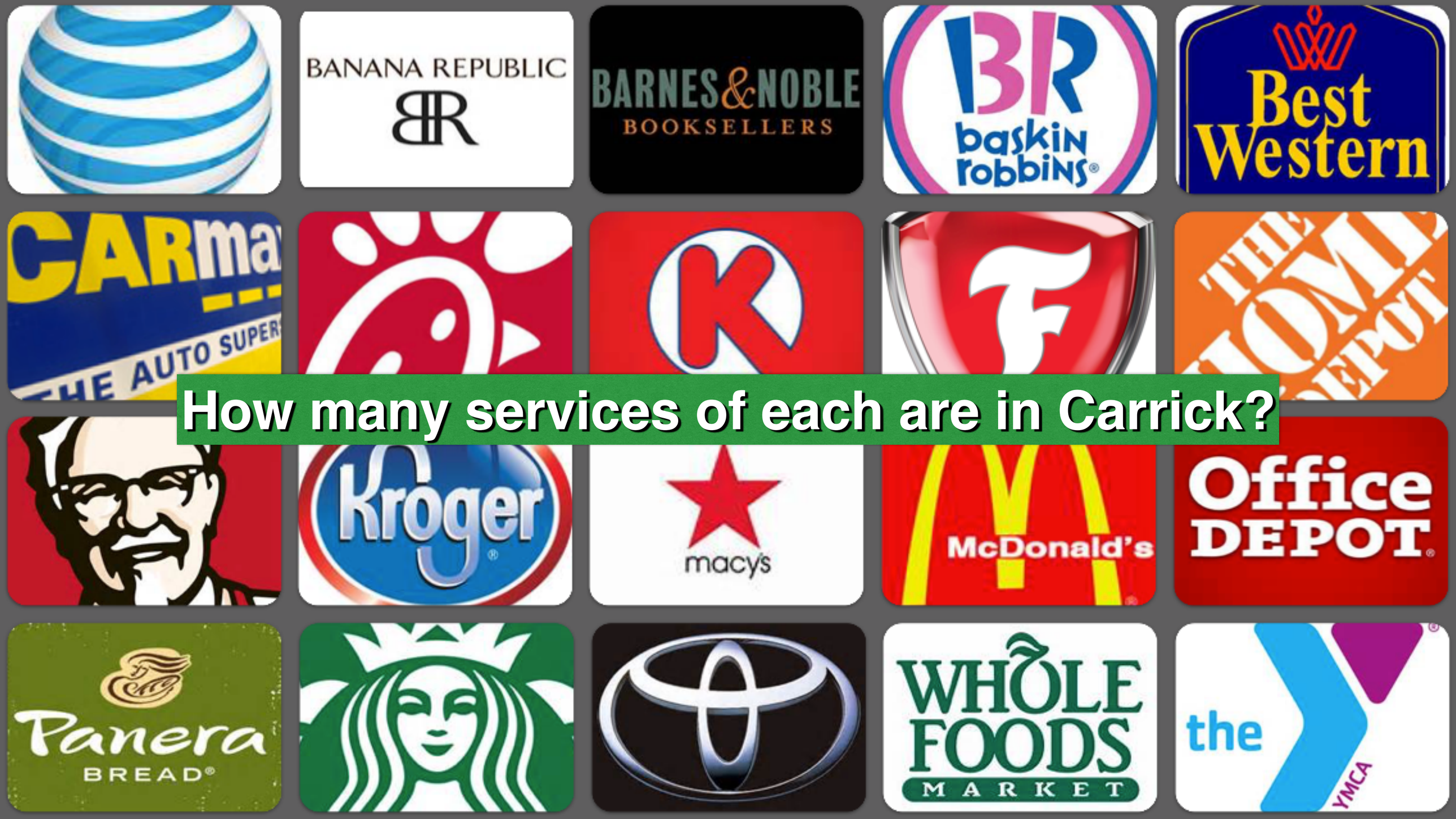

Is the number of services going to be HIGHER or LOWER?

How many services of each are in Carrick?

Will the correct # of each service actually be higher or lower than the # given?

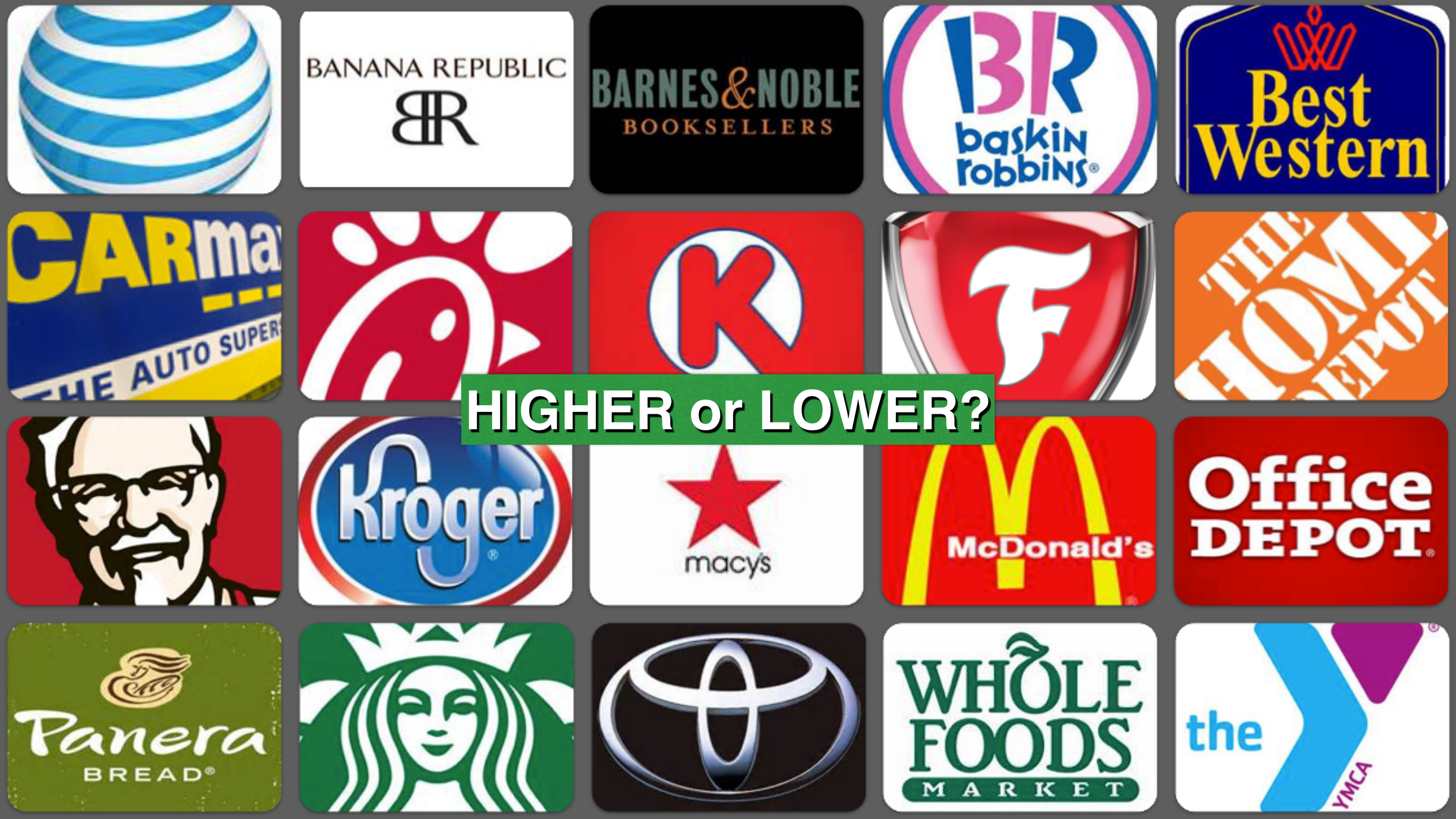

Selected Services	Possible # of Services	Higher or Lower	Correct Answer	Explanation of Service Total Numbers
AT&T	4			
Banana Republic	6			
Barnes & Noble	10			
Baskin-Robbins	22			
Best Western	15			
CarMax	5			
Chick-Fil-A	6			
Circle K	18			
Firestone Auto Care	22			
Home Depot	2			
KFC	35			
Kroger	12			
Macy's	10			
McDonald's	29			
Office Depot	12			
Panera Bread	4			
Starbucks	24			
Toyota	6			
Whole Foods Market	5			
YMCA	4			

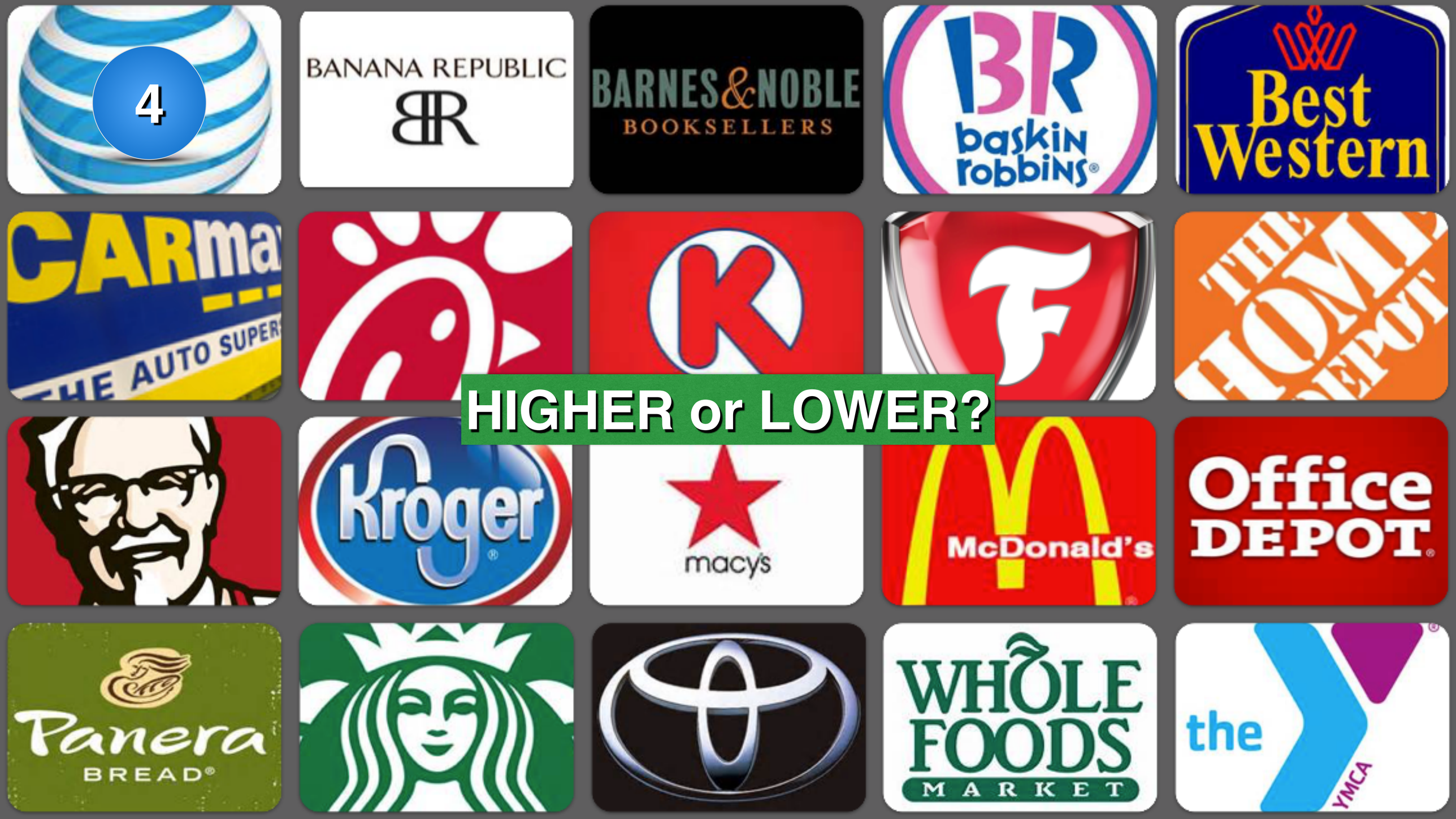

BANANA REPUBLIC
BARNES & NOBLE
BOOKSELLERS
BR
baskin robbins
Best Western
CARmax
THE AUTO SUPER
K
F
THE HOME DEPOT
HIGHER or LOWER?
Kroger
macy's
McDonald's
Office DEPOT
Panera BREAD
WHOLE FOODS MARKET
the YMCA

4

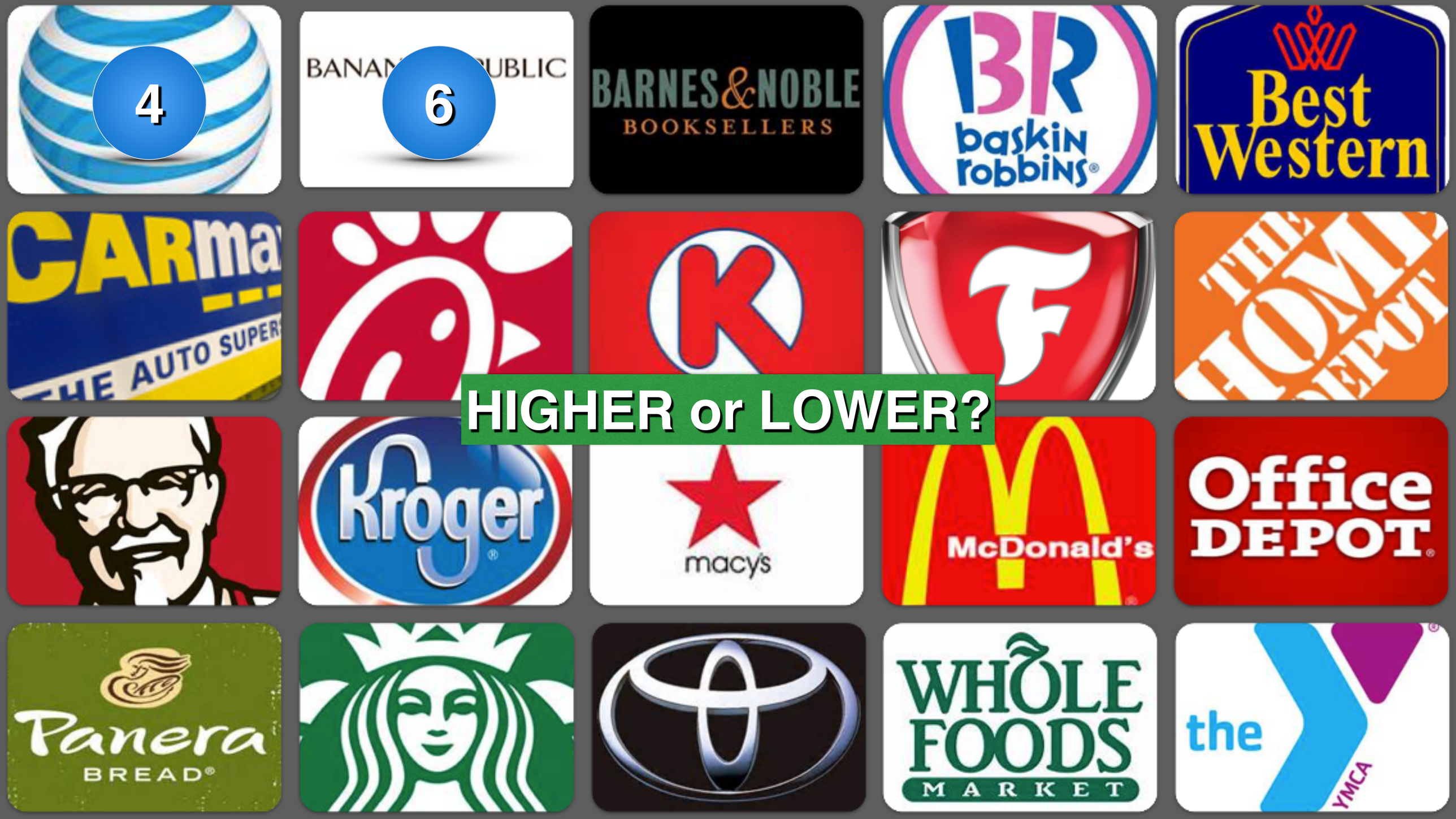

BANANA REPUBLIC
BARNES & NOBLE
BOOKSELLERS
BR
baskin robbins
Best Western
CARmax
THE AUTO SUPER
K
F
THE HOME DEPOT
HIGHER or LOWER?
Kroger
macy's
McDonald's
Office DEPOT
Panera BREAD
WHOLE FOODS MARKET
the YMCA

4
6

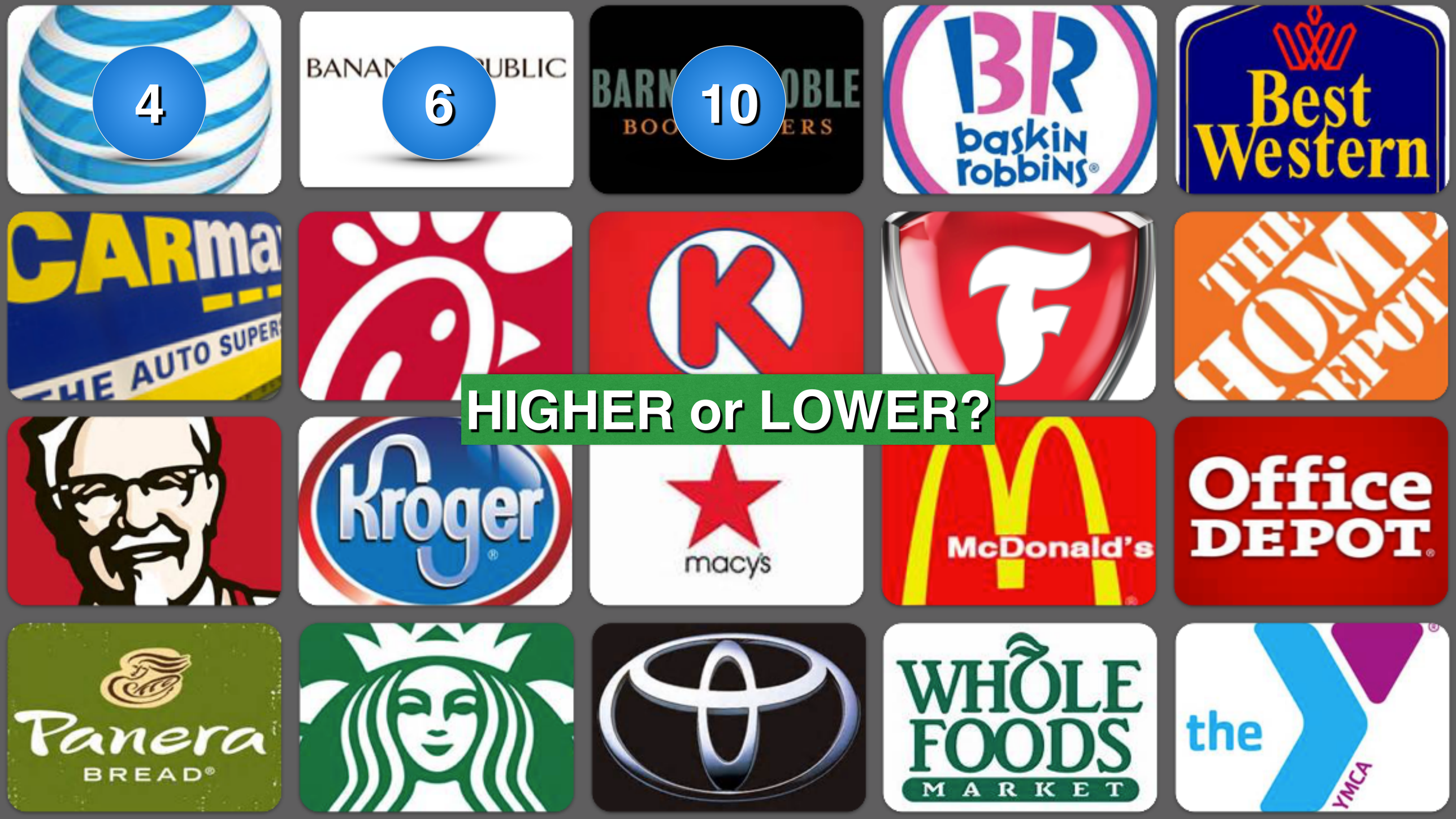

BARNES&NOBLE
BOOKSELLERS
BR
baskin robbins
Best Western
HIGHER or LOWER?
Kroger
macy's
McDonald's
Office DEPOT
Panera BREAD
WHOLE FOODS MARKET
the YMCA

4
6
10

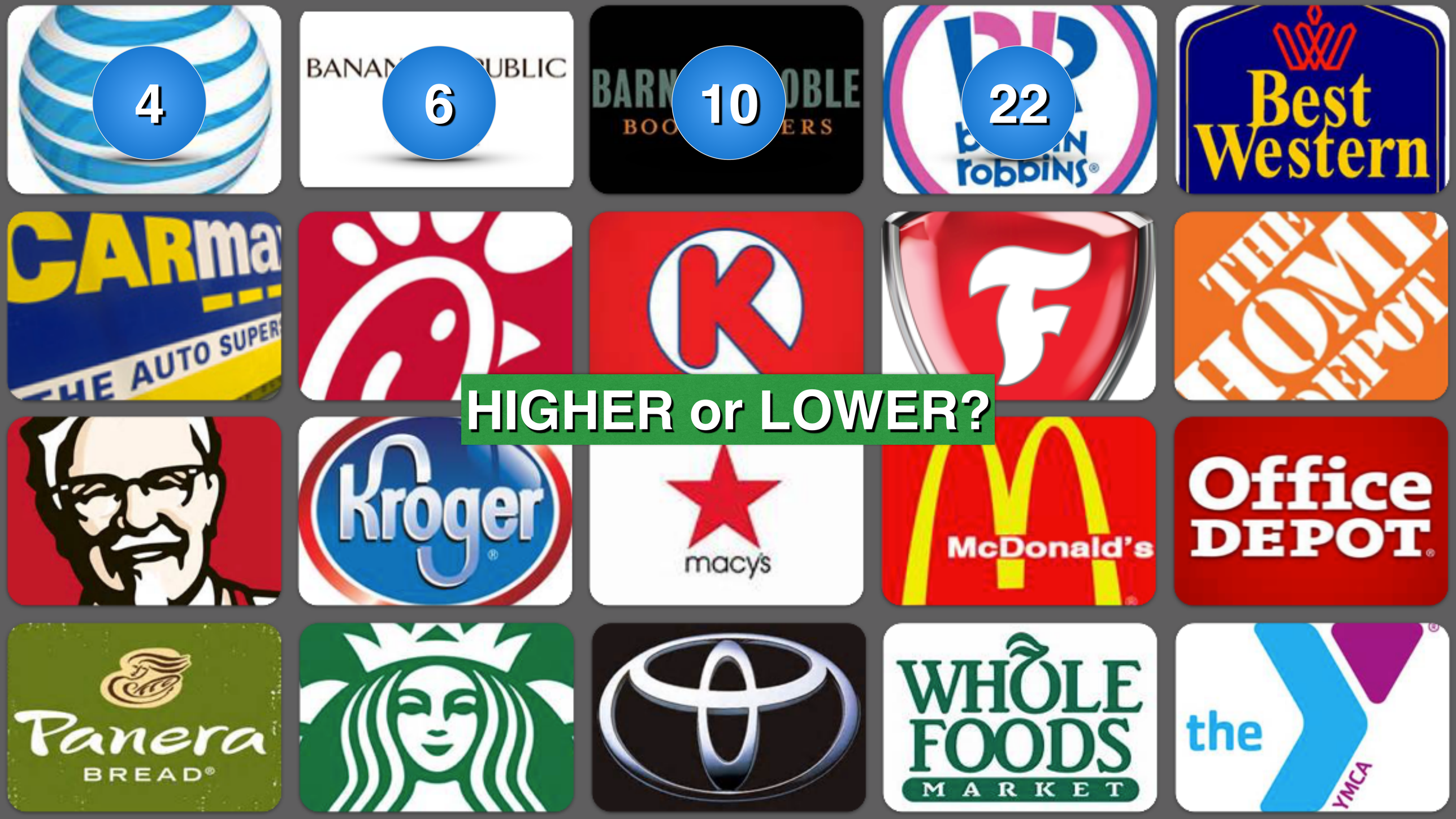

BR
baskin robbins
Best Western
CARma
THE AUTO SUPER
HIGHER or LOWER?
Kroger
macy's
McDonald's
Office DEPOT
Panera BREAD
WHOLE FOODS MARKET
the YMCA

4
6
10
22
Best Western
HIGHER or LOWER?
Kroger
macy's
McDonald's
Office DEPOT
Panera BREAD
WHOLE FOODS MARKET

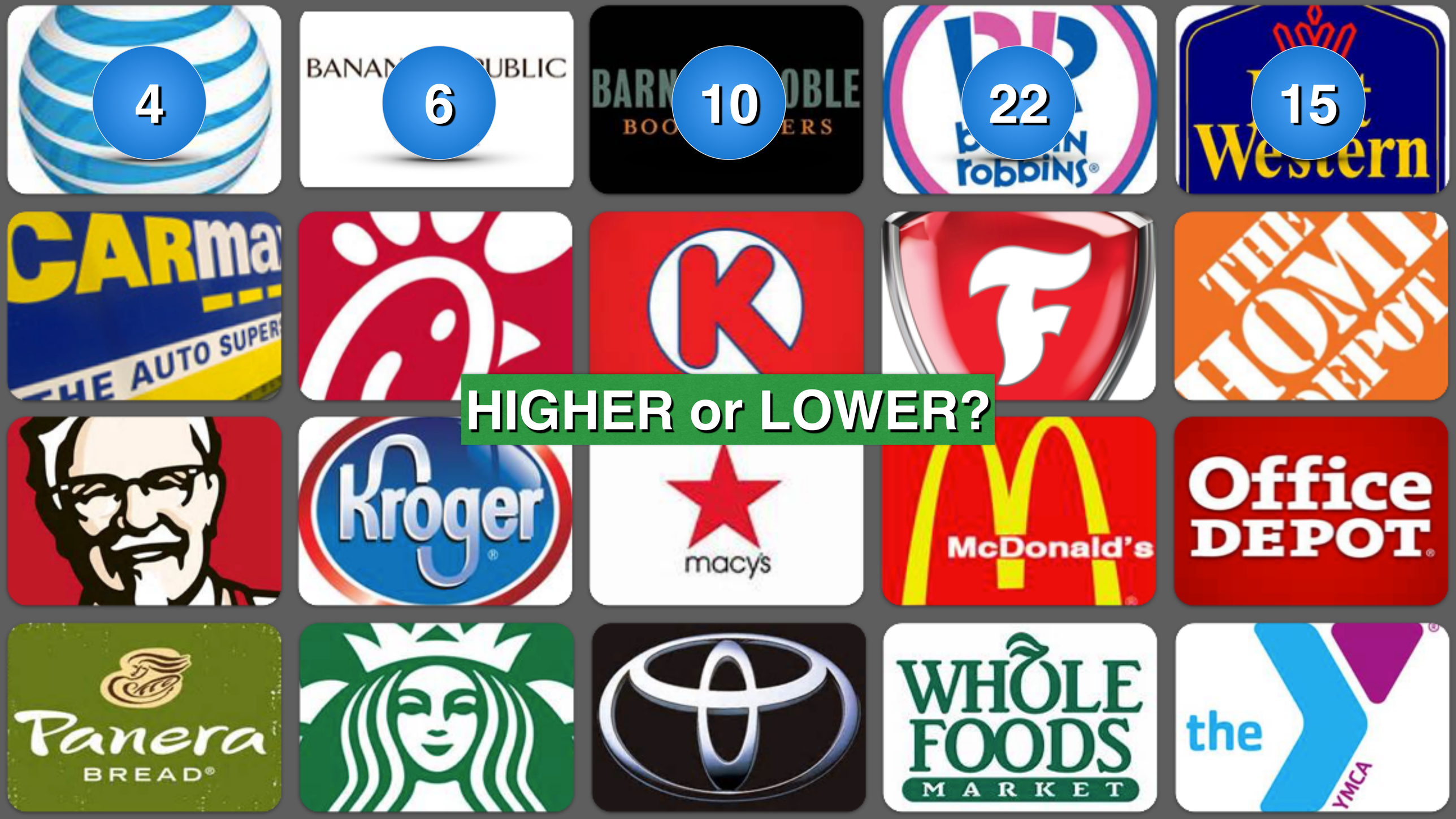

the YMCA

4
6
10
22
15
HIGHER or LOWER?
Kroger
macy's
McDonald's
Office DEPOT
Panera BREAD
WHOLE FOODS MARKET

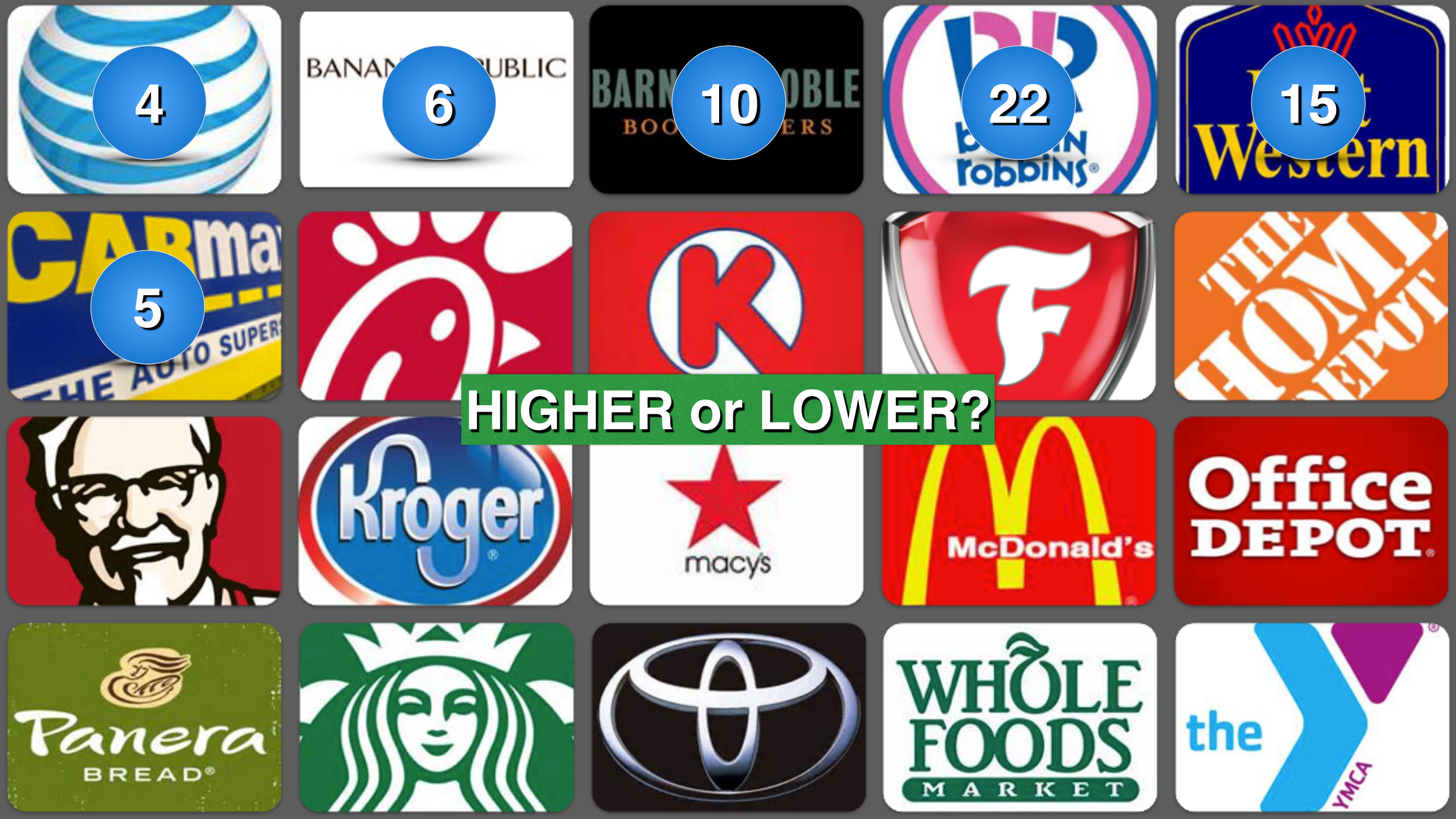

the YMCA

4
6
10
22
15
5
HIGHER or LOWER?
Kroger
macy's
McDonald's
Office DEPOT
Panera BREAD
WHOLE FOODS MARKET

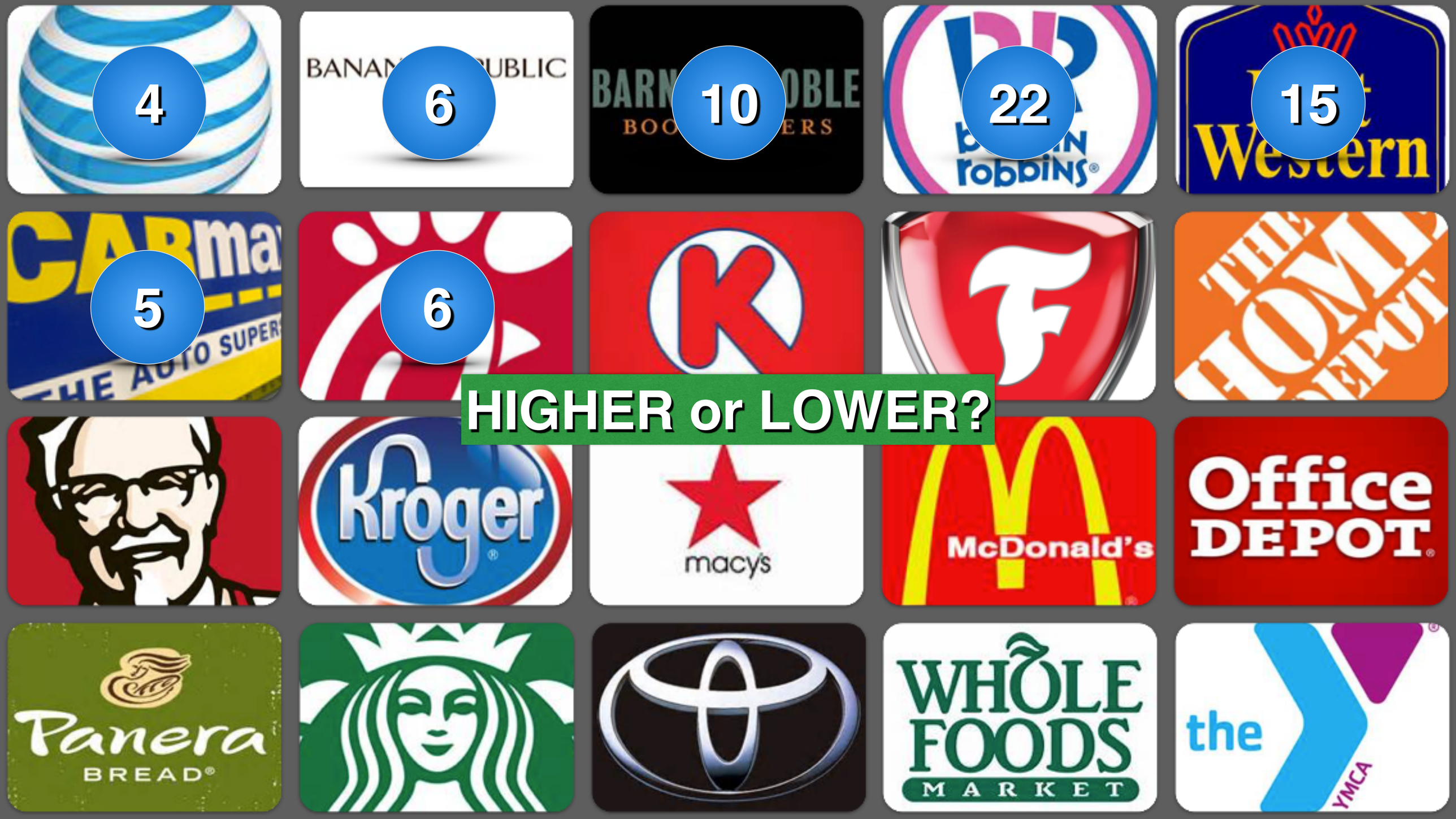

the YMCA

4
6
10
22
15
5
6
HIGHER or LOWER?
Kroger
macy's
McDonald's
Office DEPOT
Panera BREAD
WHOLE FOODS MARKET

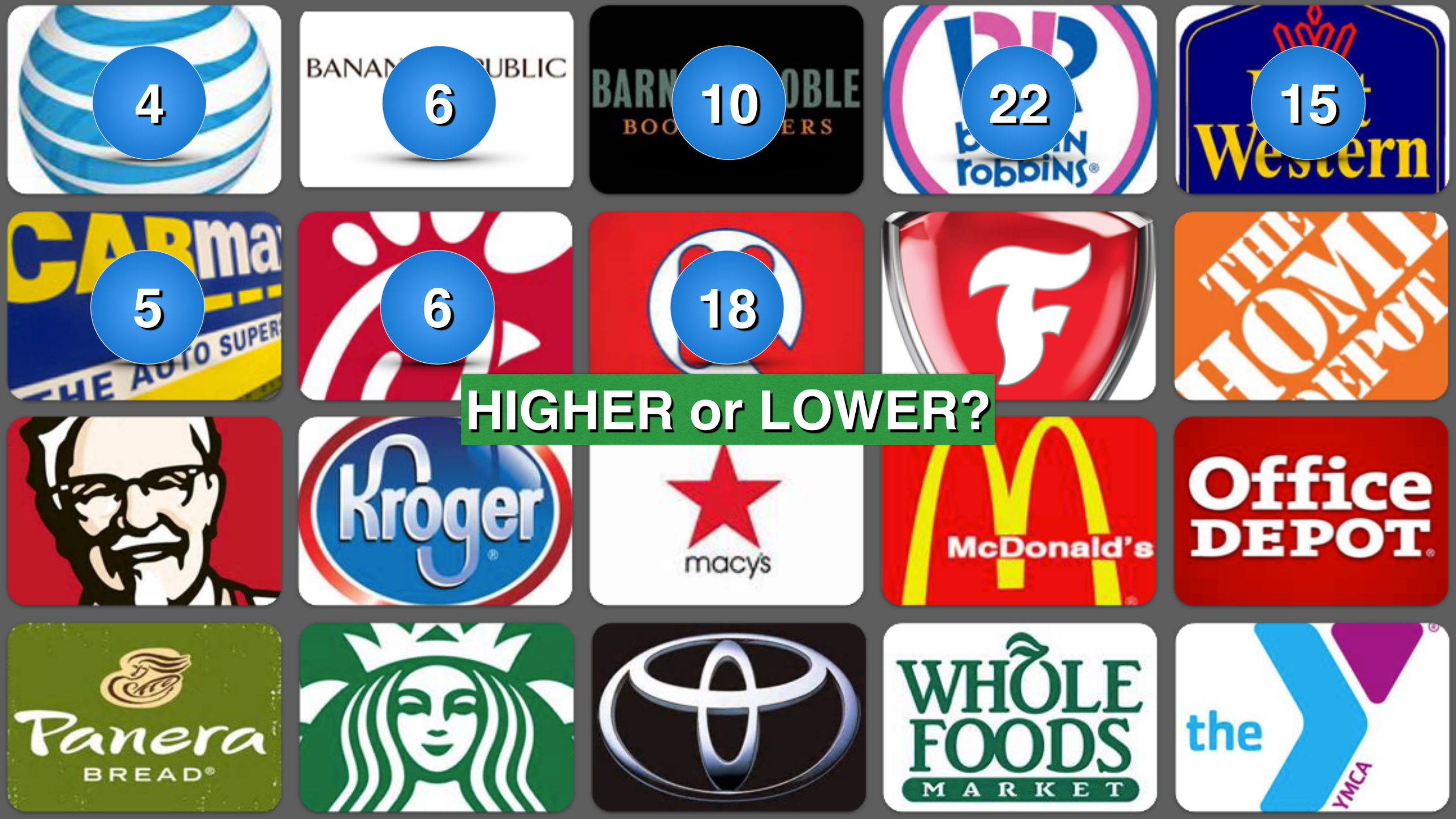

the YMCA

4
6
10
22
15
5
6
18
HIGHER or LOWER?
Kroger
macy's
McDonald's
Office DEPOT
Panera BREAD
WHOLE FOODS MARKET

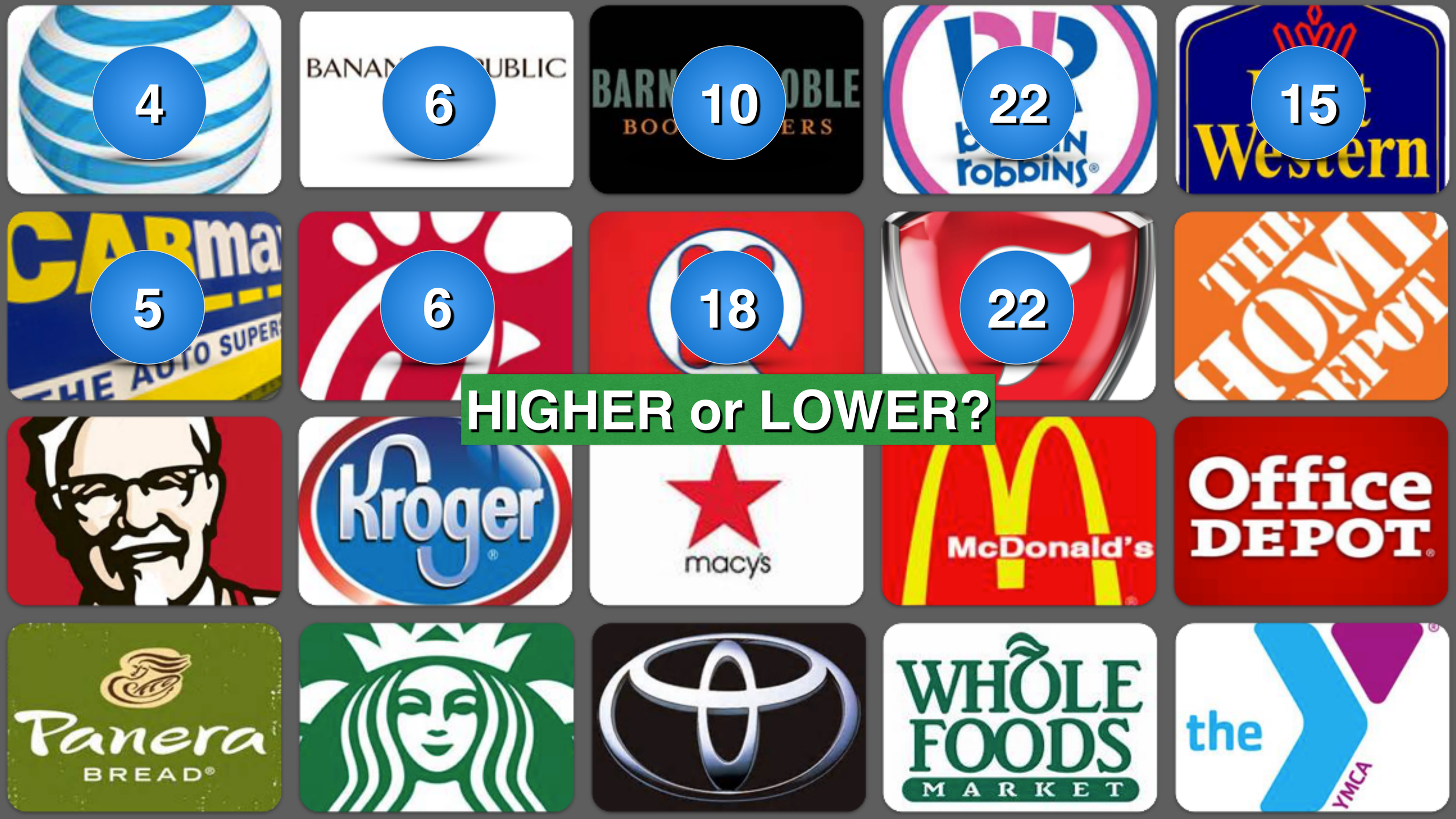

the YMCA

4
6
10
22
15
5
6
18
22
HIGHER or LOWER?
Kroger
macy's
McDonald's
Office DEPOT
Panera BREAD
WHOLE FOODS MARKET

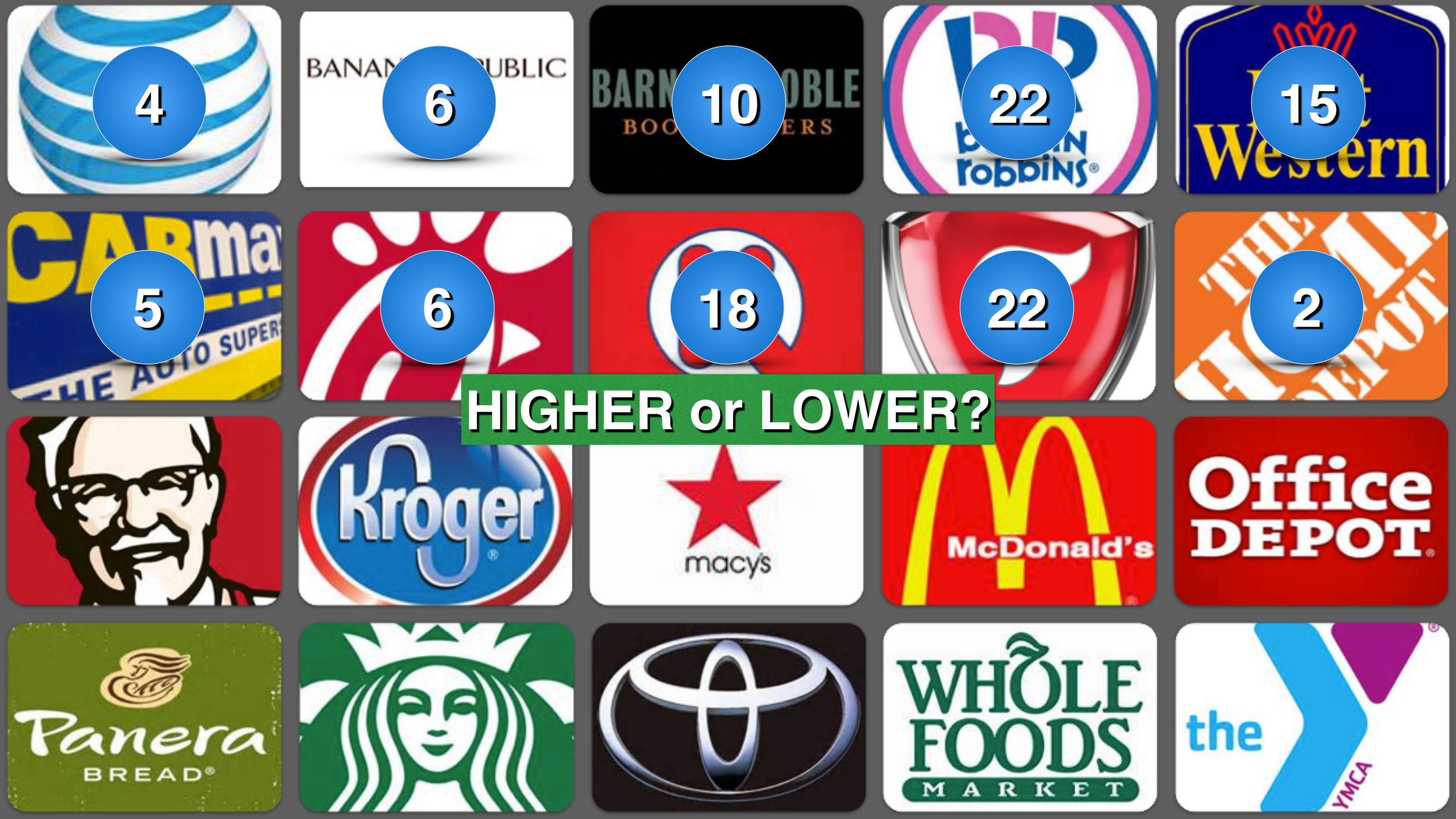

the YMCA

4
6
10
22
15
5
6
18
22
2
HIGHER or LOWER?
Kroger
macy's
McDonald's
Office DEPOT
Panera BREAD
WHOLE FOODS MARKET
the YMCA

HIGHER or LOWER?

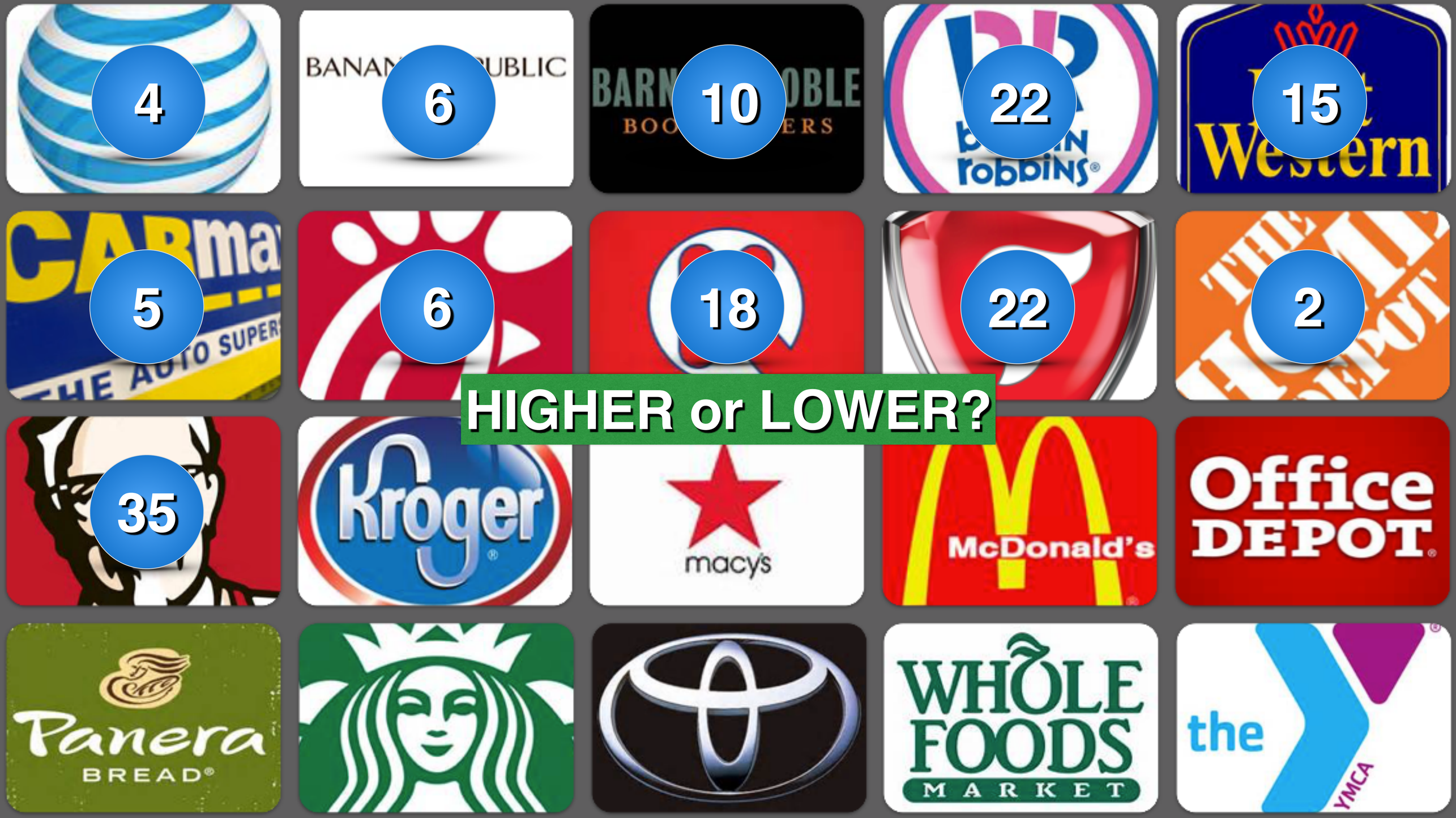

HIGHER or LOWER?

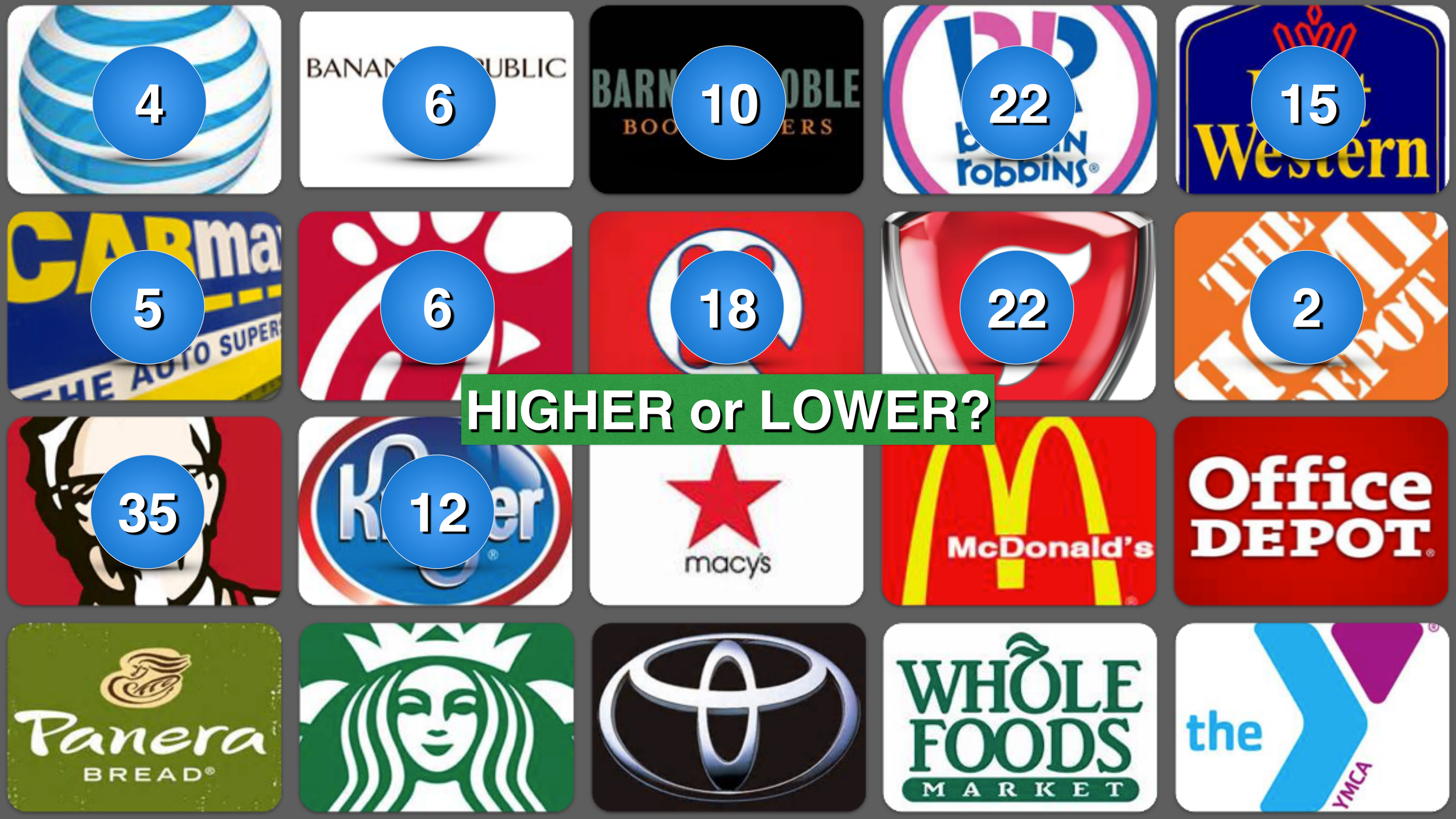

HIGHER or LOWER?

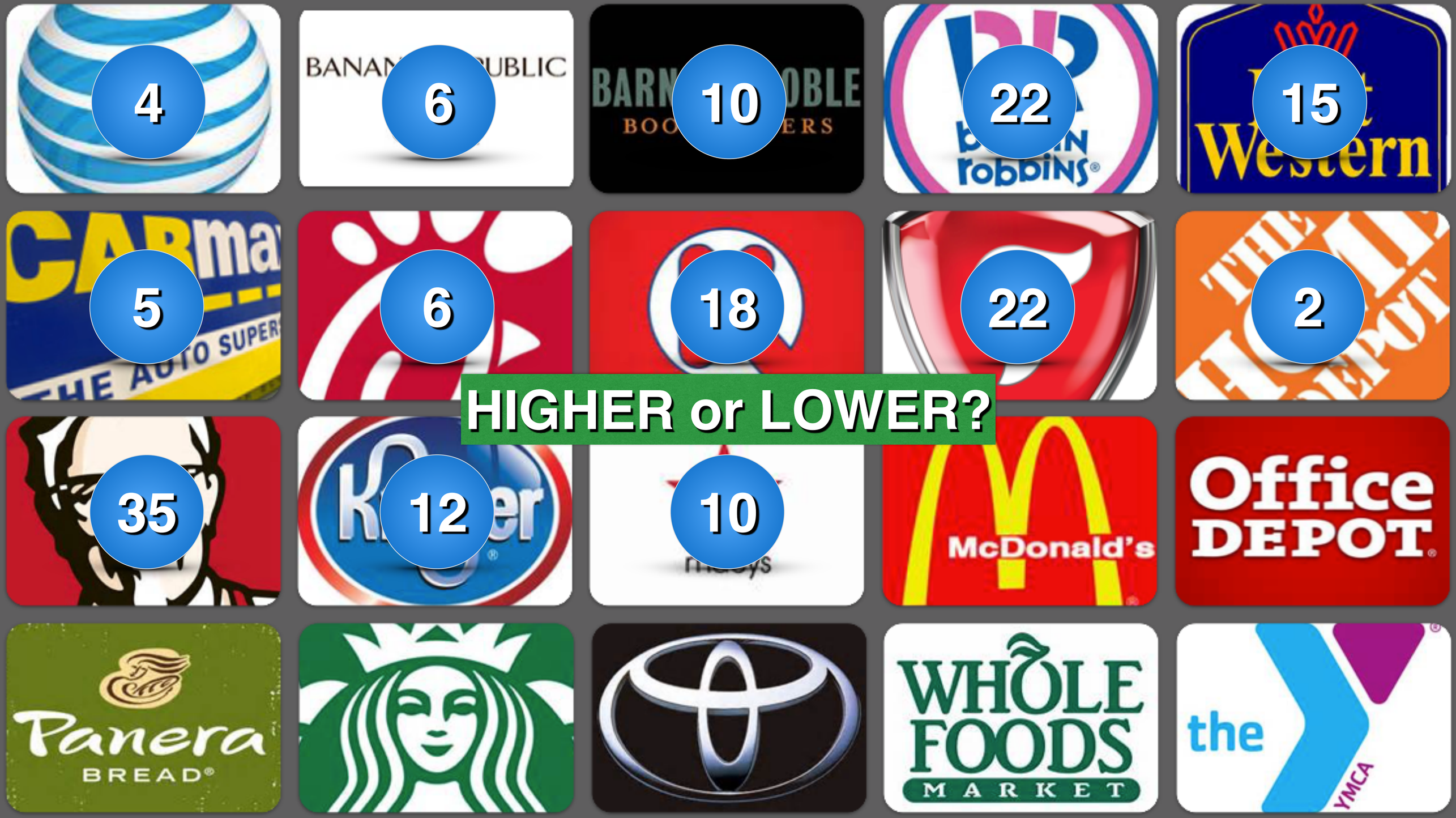

HIGHER or LOWER?

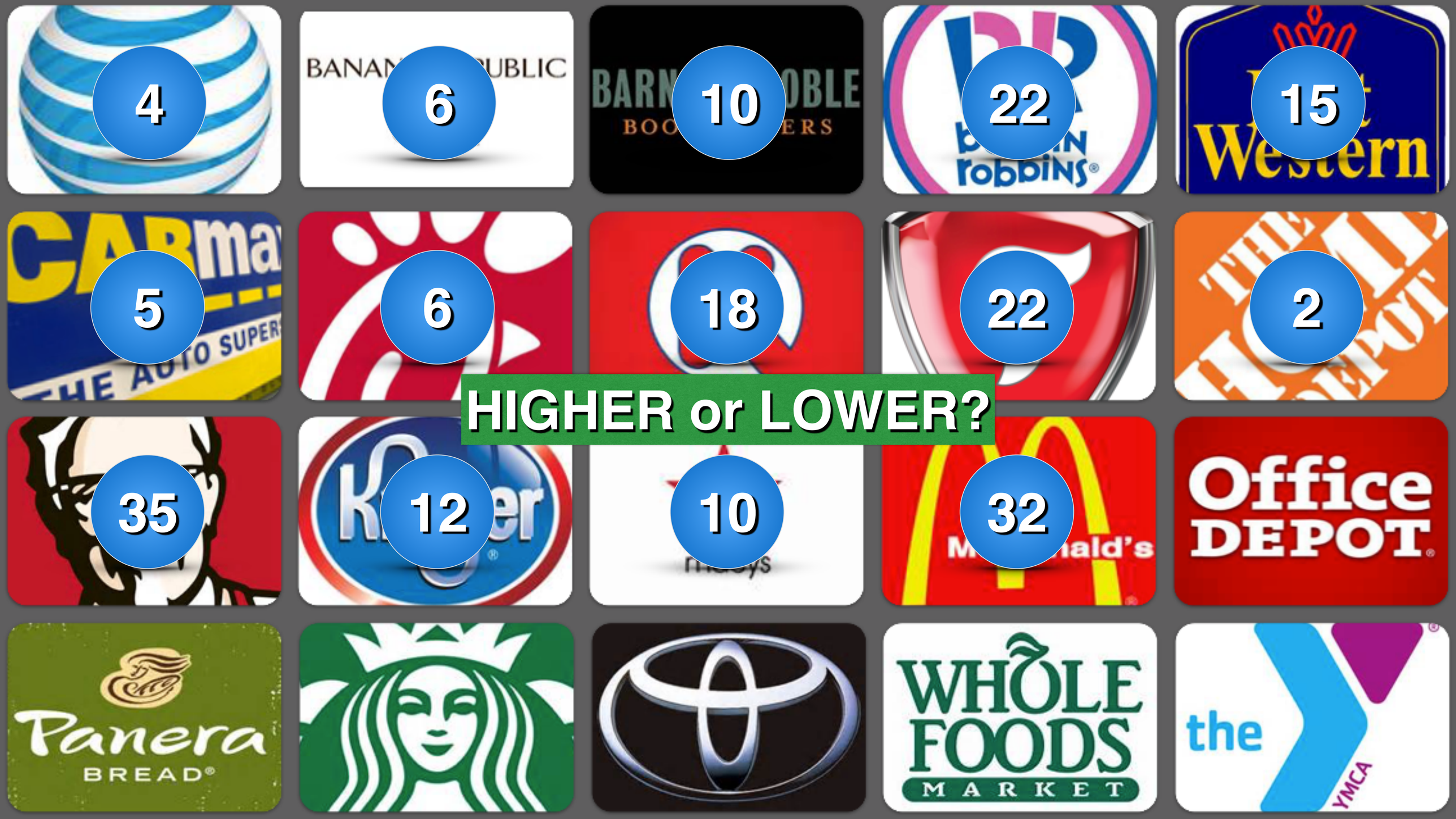

HIGHER or LOWER?

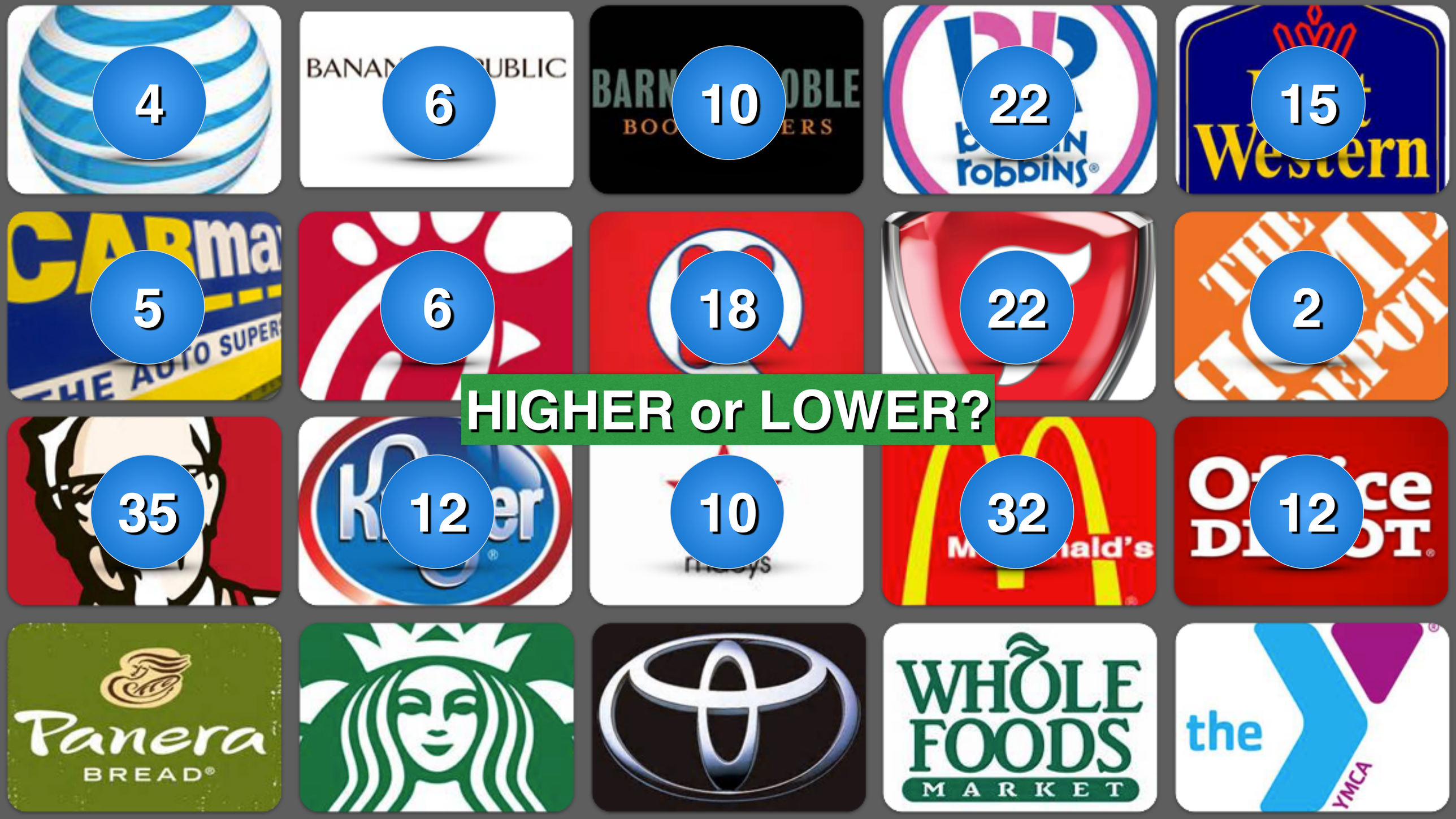

HIGHER or LOWER?

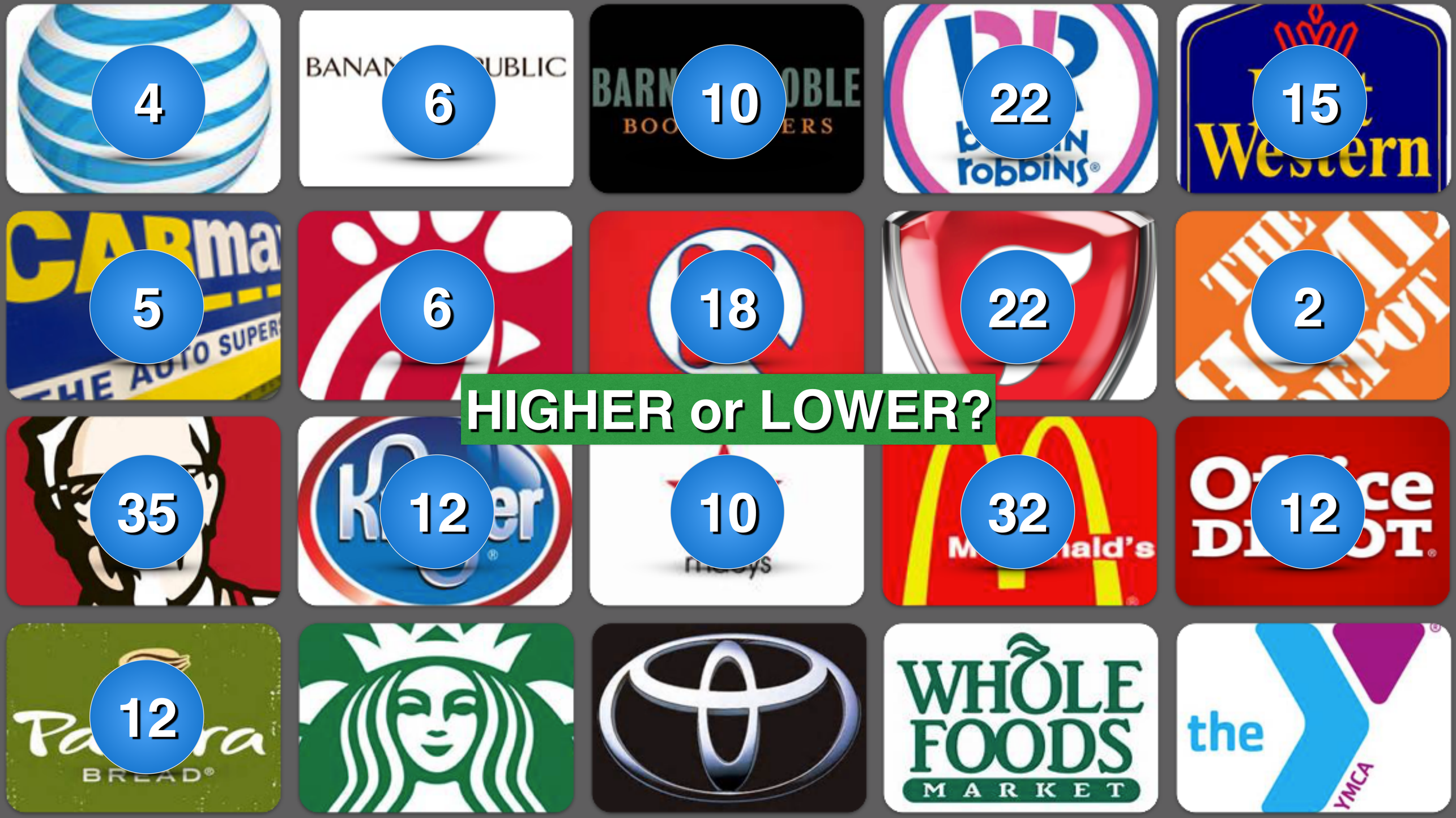

HIGHER or LOWER?

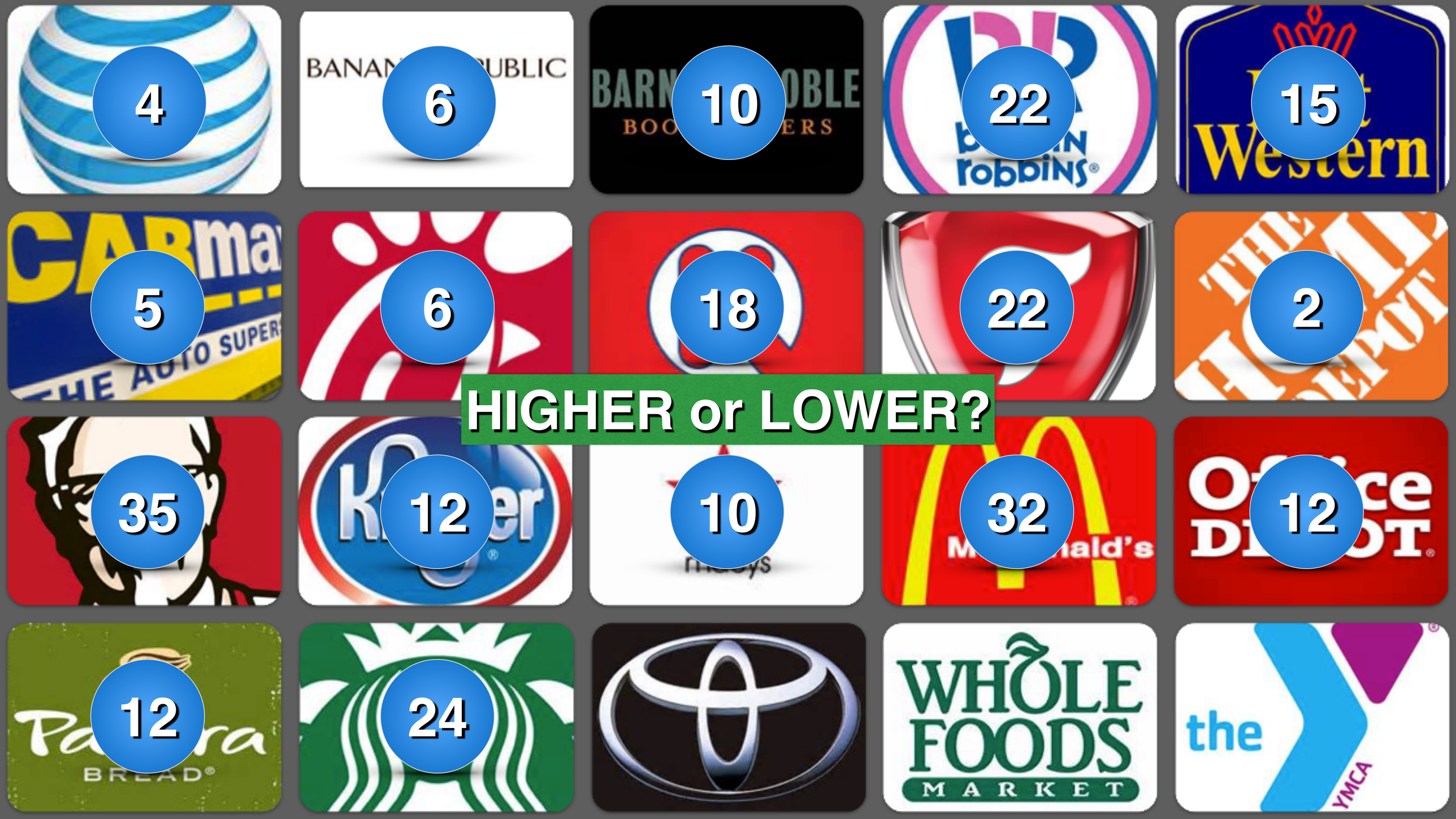

HIGHER or LOWER?

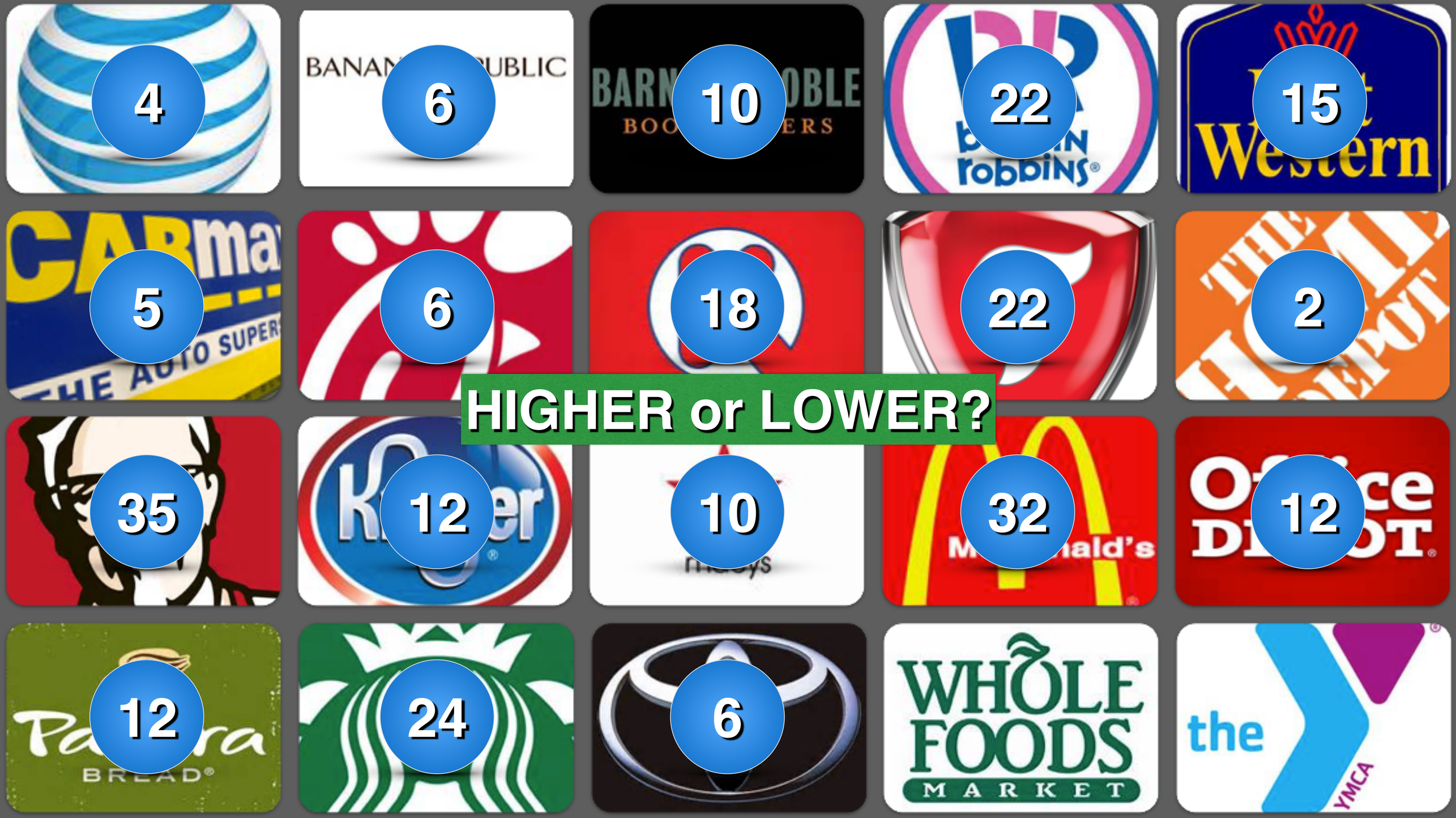

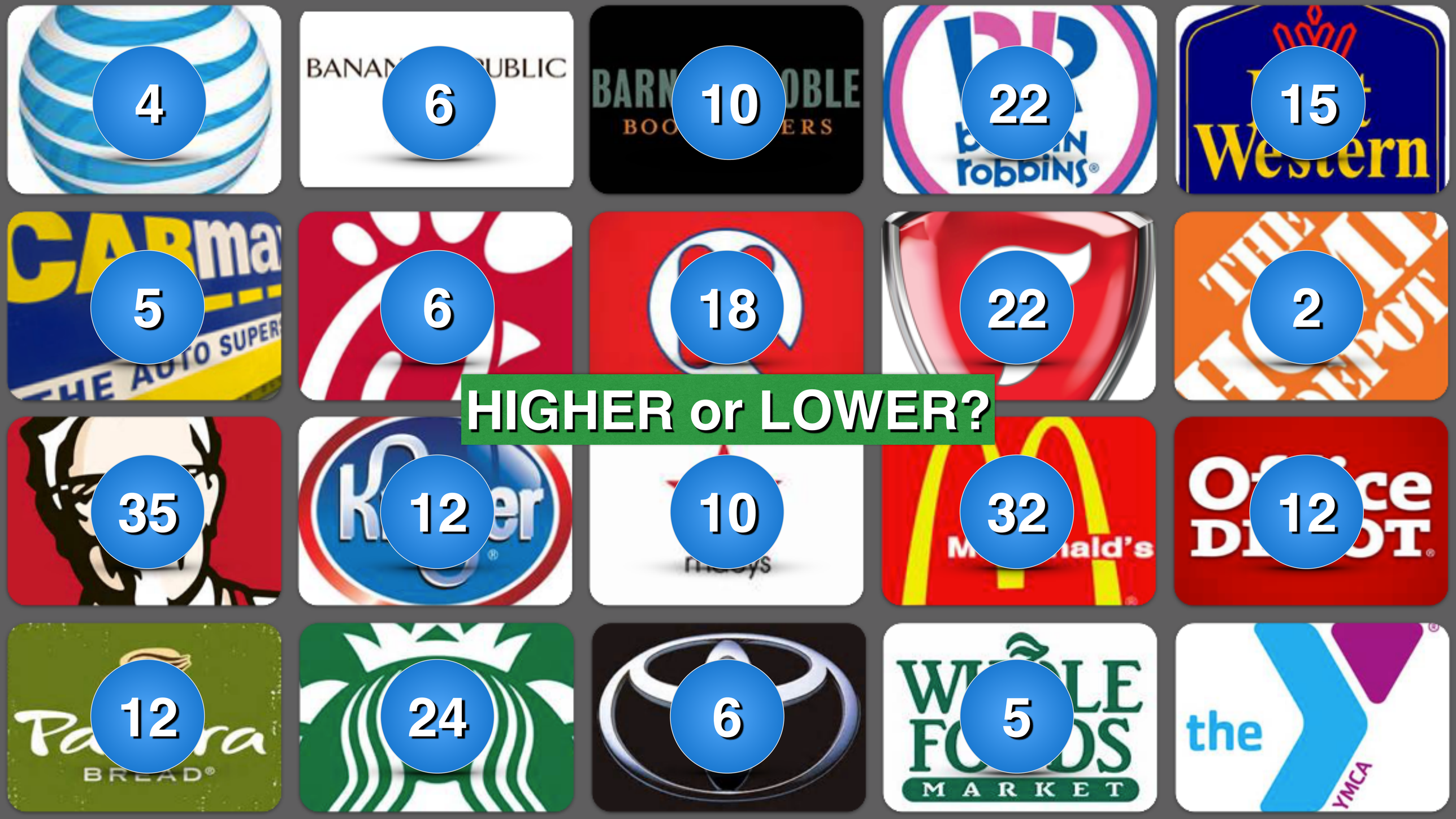
HIGHER or LOWER?
4
6
10
22
15
5
6
18
22
2
35
12
10
32
12
12
24
6
5

HIGHER or LOWER?

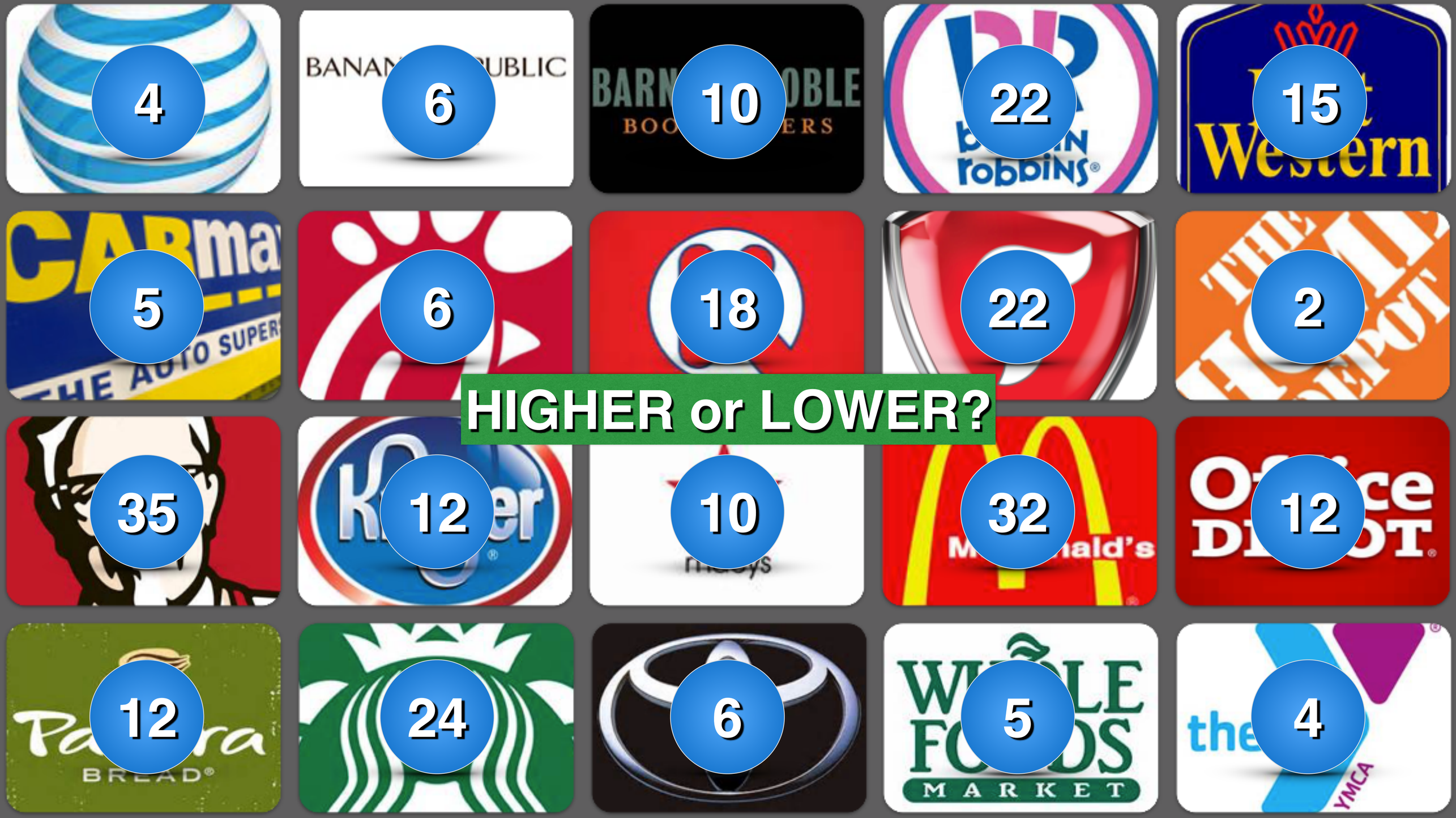

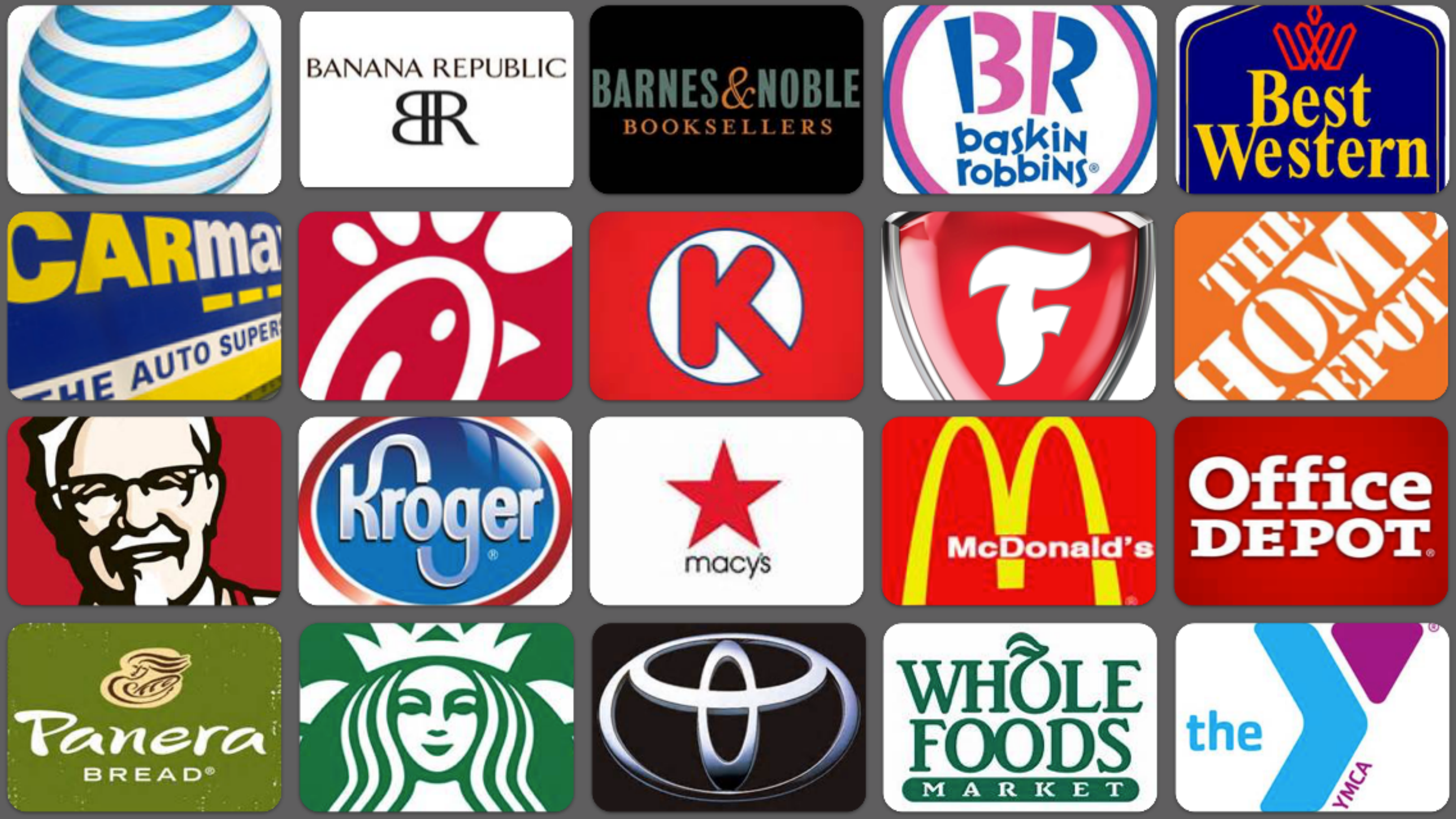
BANANA REPUBLIC
BR
BARNES&NOBLE
BOOKSELLERS
BR
baskin robbins
Best Western
CARma
THE AUTO SUPER
K
F
THE HOME DEPOT
Kroger
macy's
McDonald's
Office DEPOT
Panera
BREAD
WHOLE FOODS
MARKET
the
YMCA

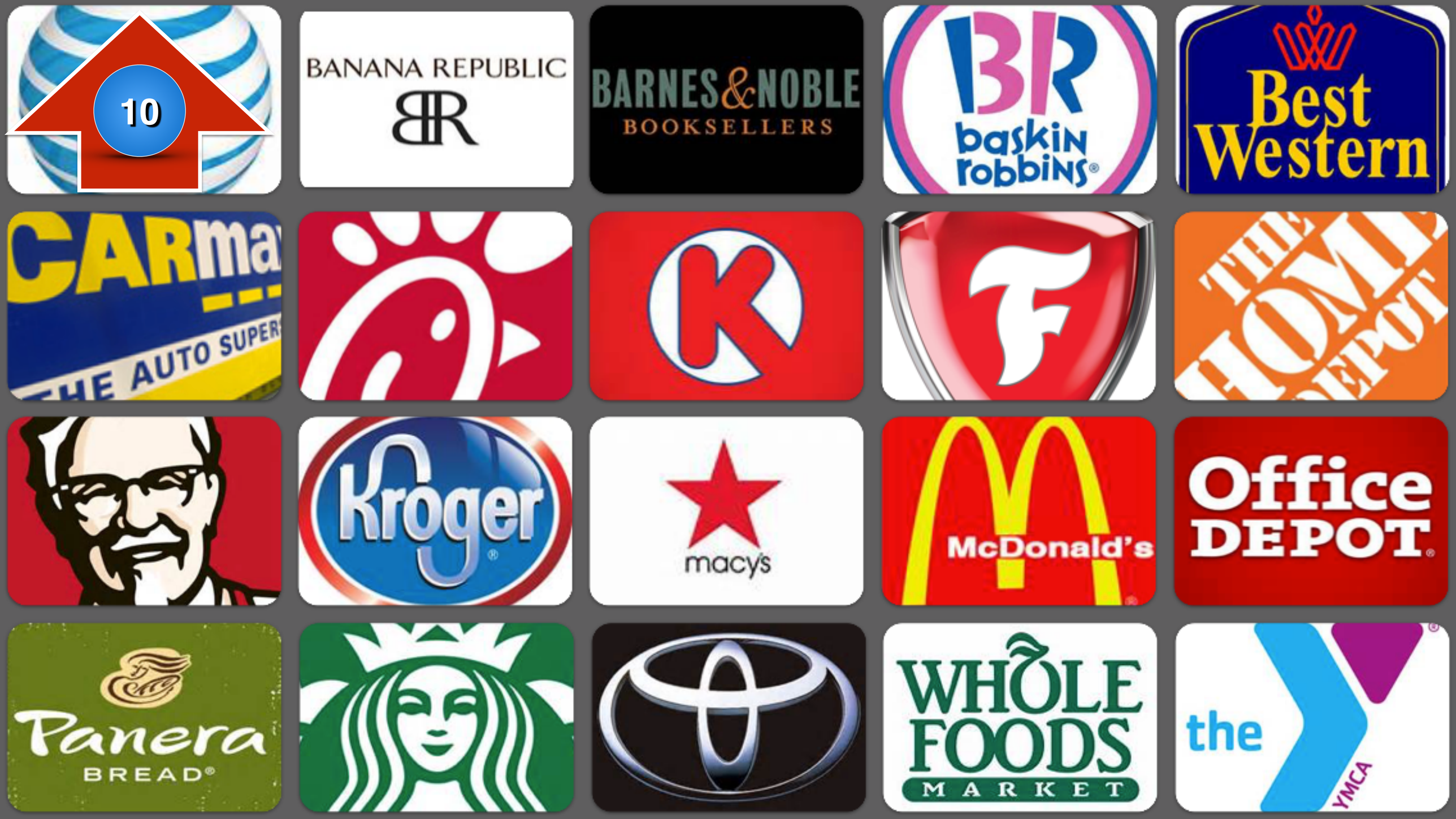
10
BANANA REPUBLIC
BARNES&NOBLE
BOOKSELLERS
BR
baskin robbins
Best Western
CARma
THE AUTO SUPER
K
F
THE HOME DEPOT
Kroger
macy's
McDonald's
Office DEPOT
Panera
BREAD
WHOLE FOODS
MARKET
the
YMCA

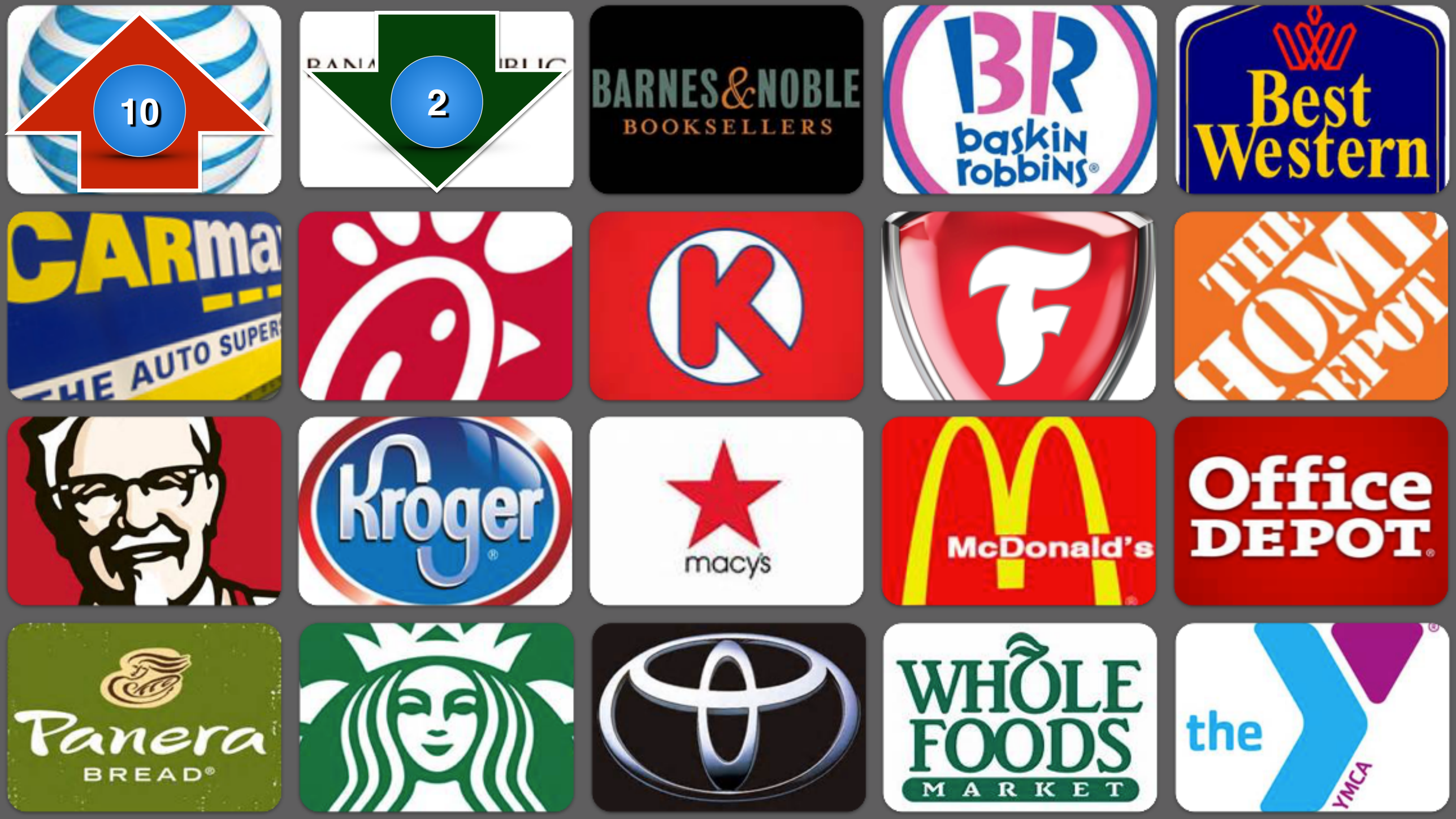
10
2
BARNES&NOBLE
BOOKSELLERS
BR
baskin robbins
Best Western
CARma
THE AUTO SUPER
K
F
THE HOME DEPOT
Kroger
macy's
McDonald's
Office DEPOT
Panera
BREAD
WHOLE FOODS
MARKET
the
YMCA

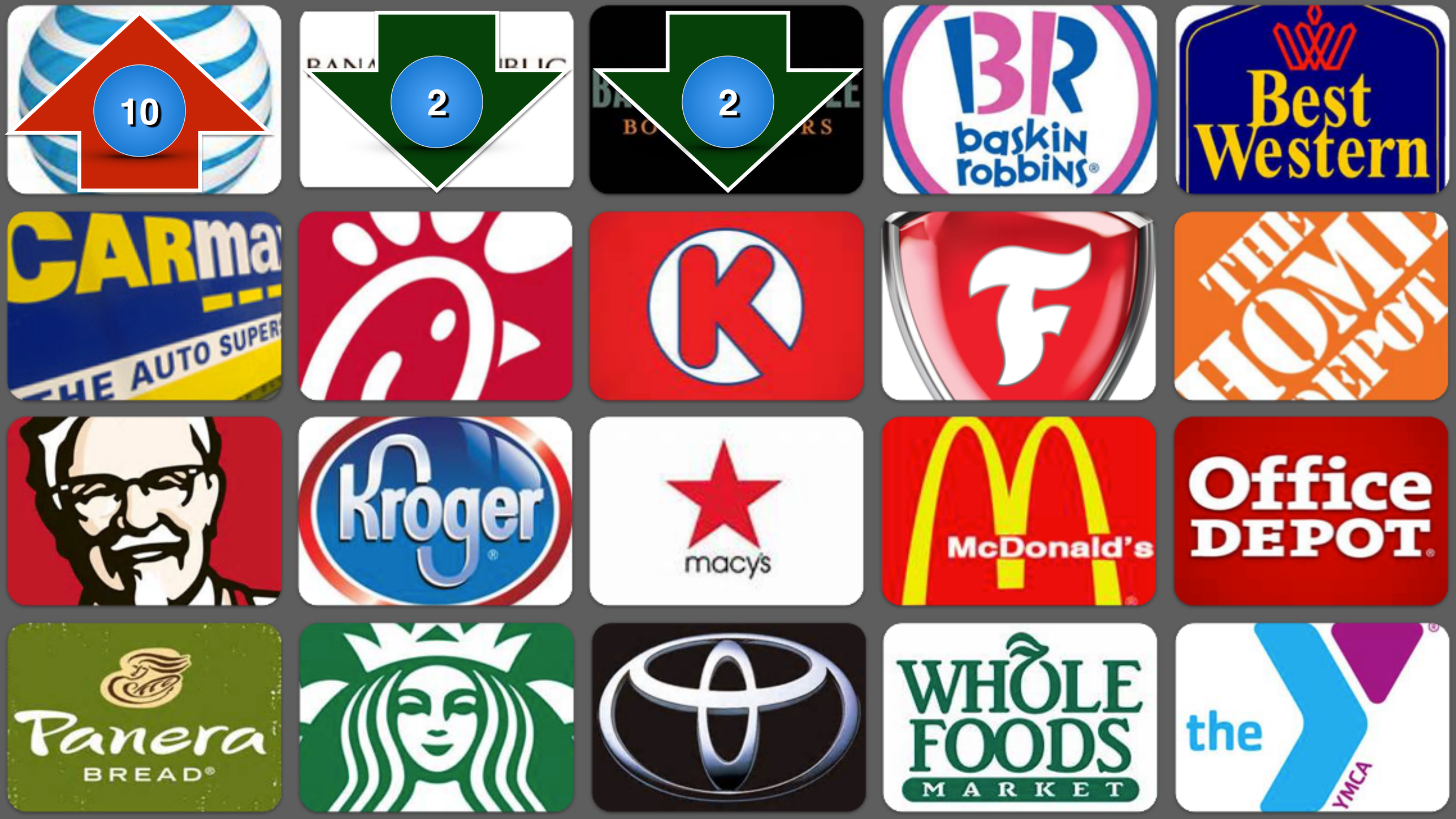
10
2
2
BR
baskin robbins
Best Western
CARmax
THE AUTO SUPER
K
F
THE HOME DEPOT
Kroger
macy's
McDonald's
Office DEPOT
Panera BREAD
WHOLE FOODS MARKET
the YMCA

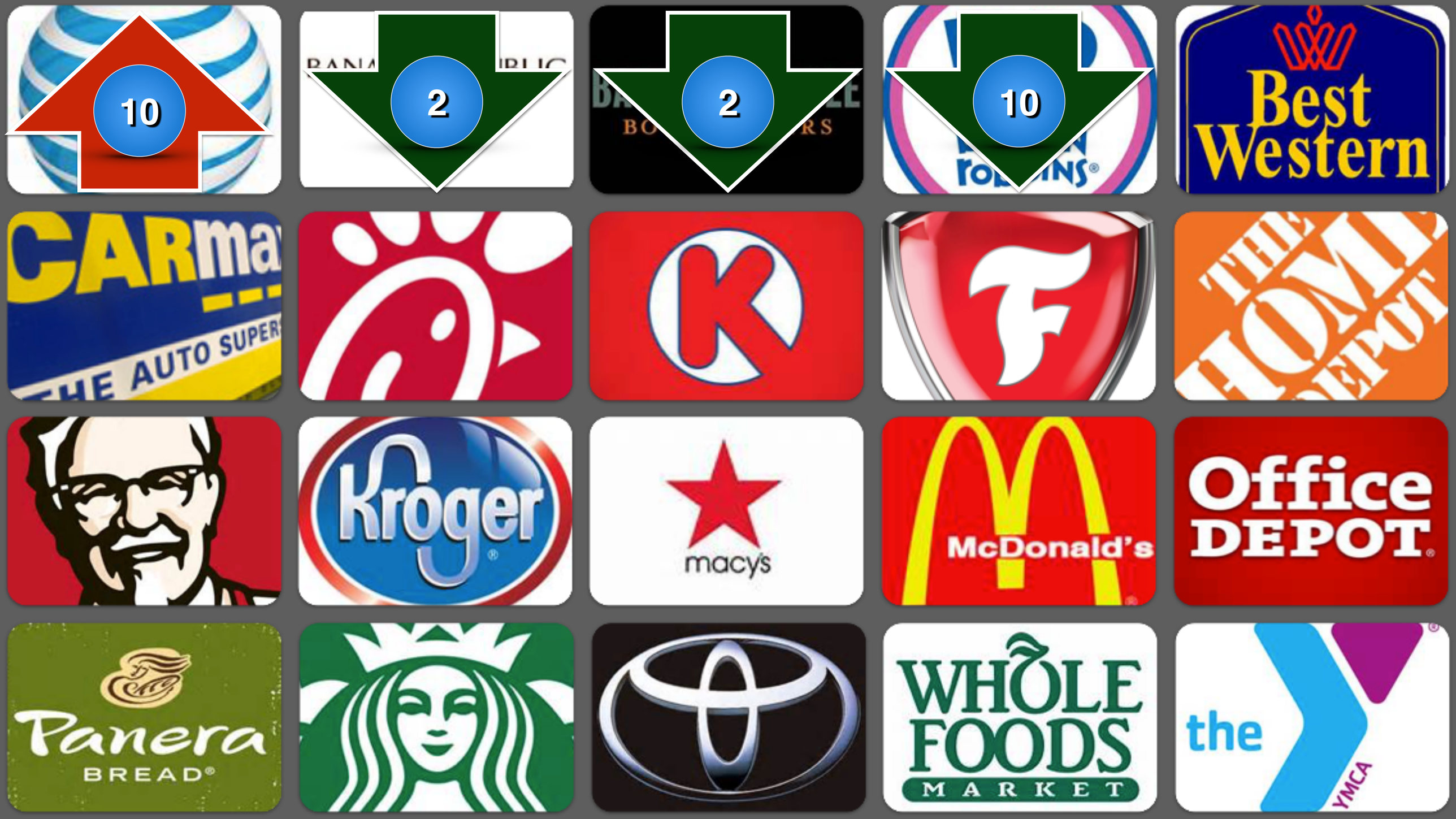
10
2
2

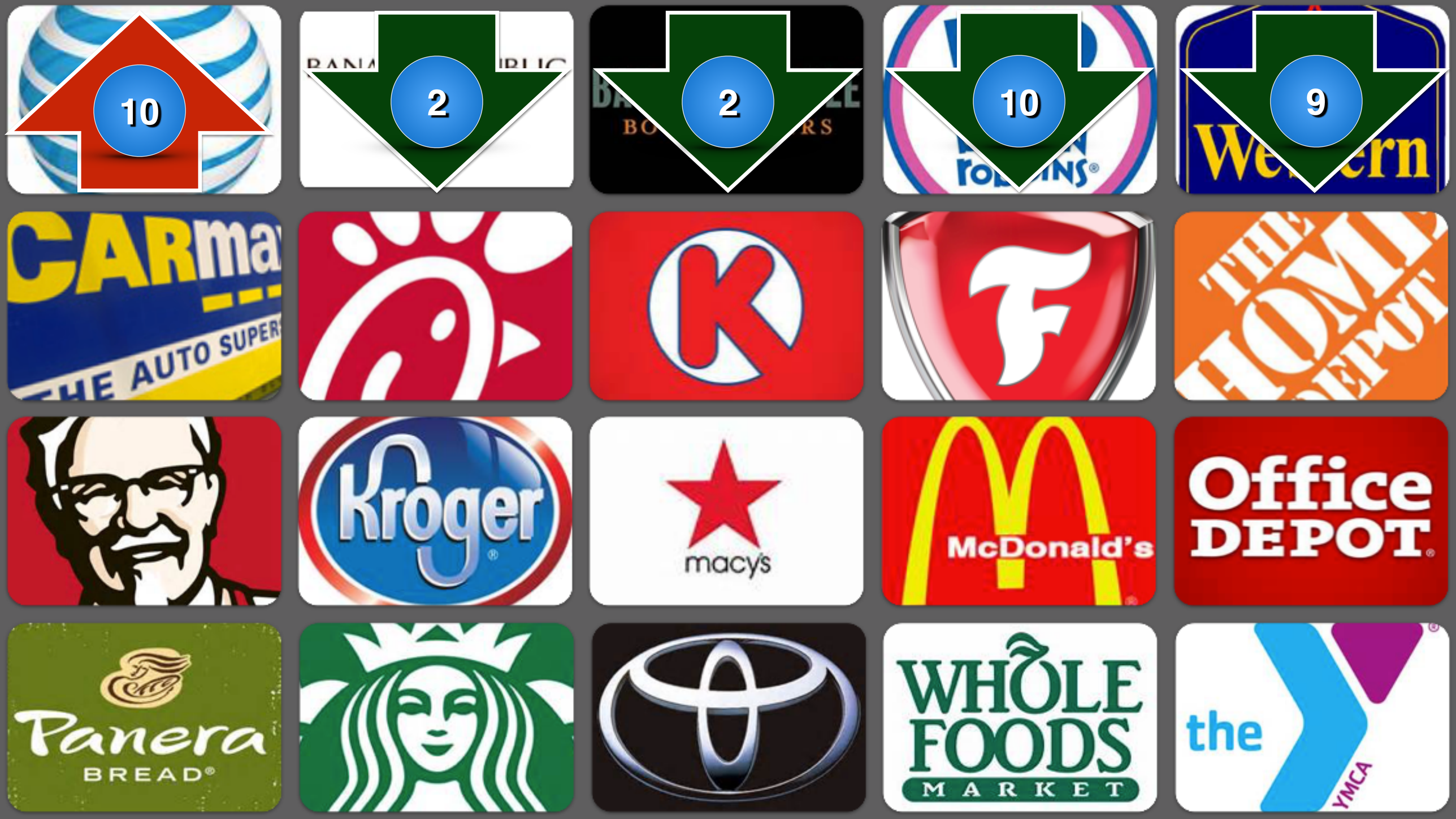

10
Best Western
CARmax
THE AUTO SUPER
K
F
THE HOME DEPOT
Kroger
macys
McDonald's
Office DEPOT
Panera BREAD
WHOLE FOODS MARKET
the YMCA

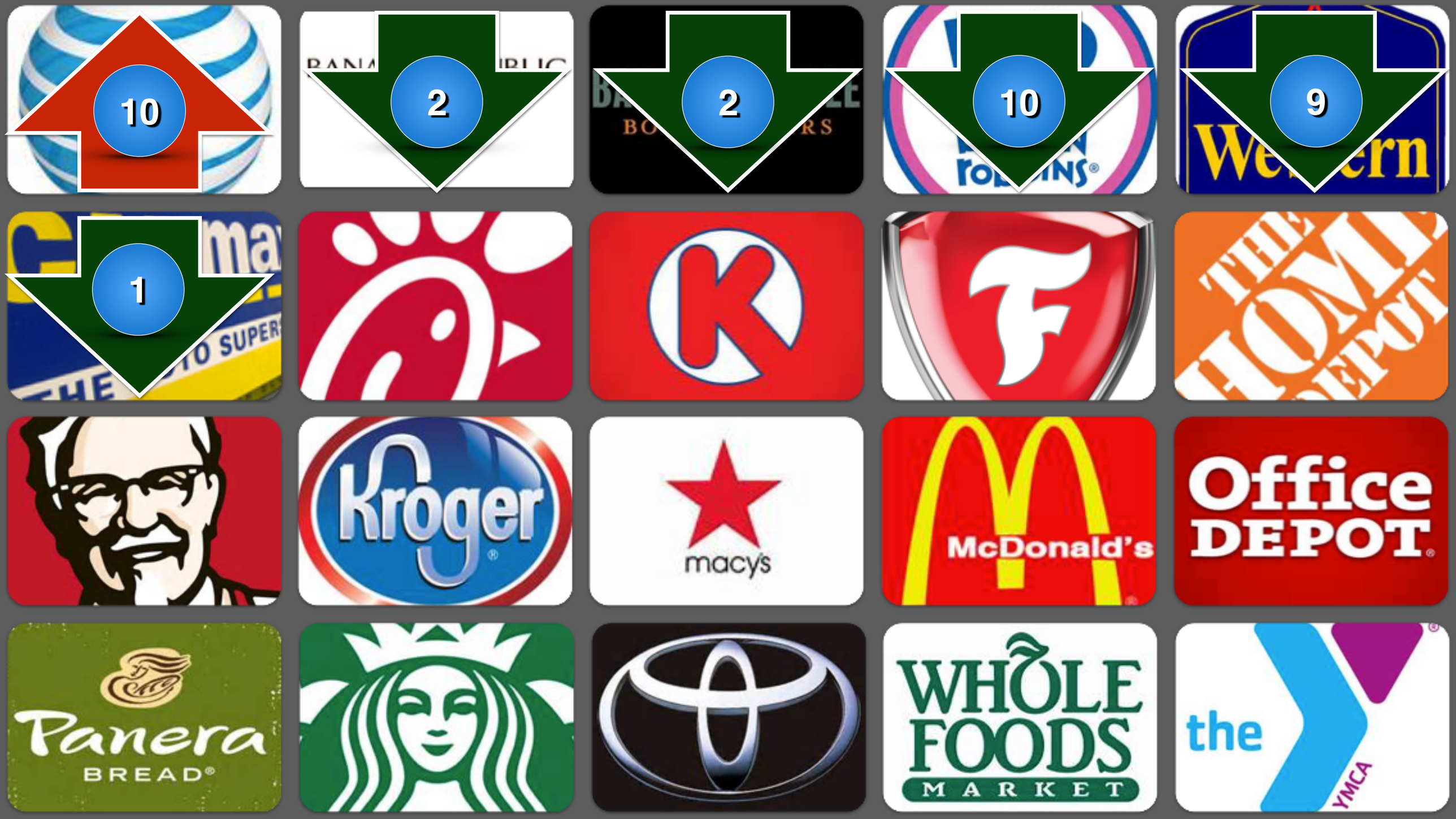

10
2
2
10
9
CARma
THE AUTO SUPER
K
F
THE HOME DEPOT
Kroger
macys
McDonald's
Office DEPOT
Panera BREAD
WHOLE FOODS MARKET
the YMCA

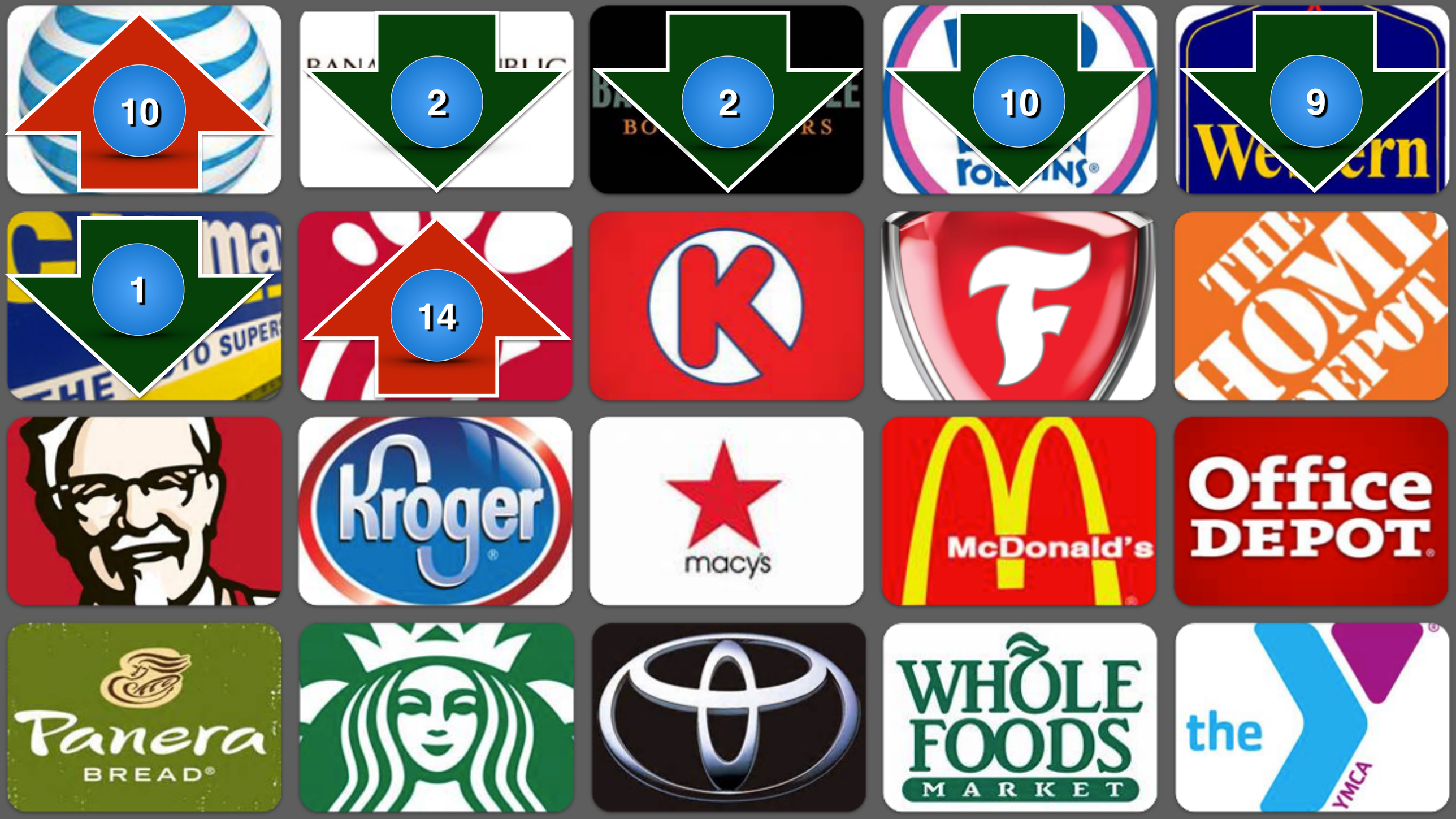

10
2
2
10
9
1
Kroger
macys
McDonald's
Office DEPOT
Panera BREAD
WHOLE FOODS MARKET
the YMCA

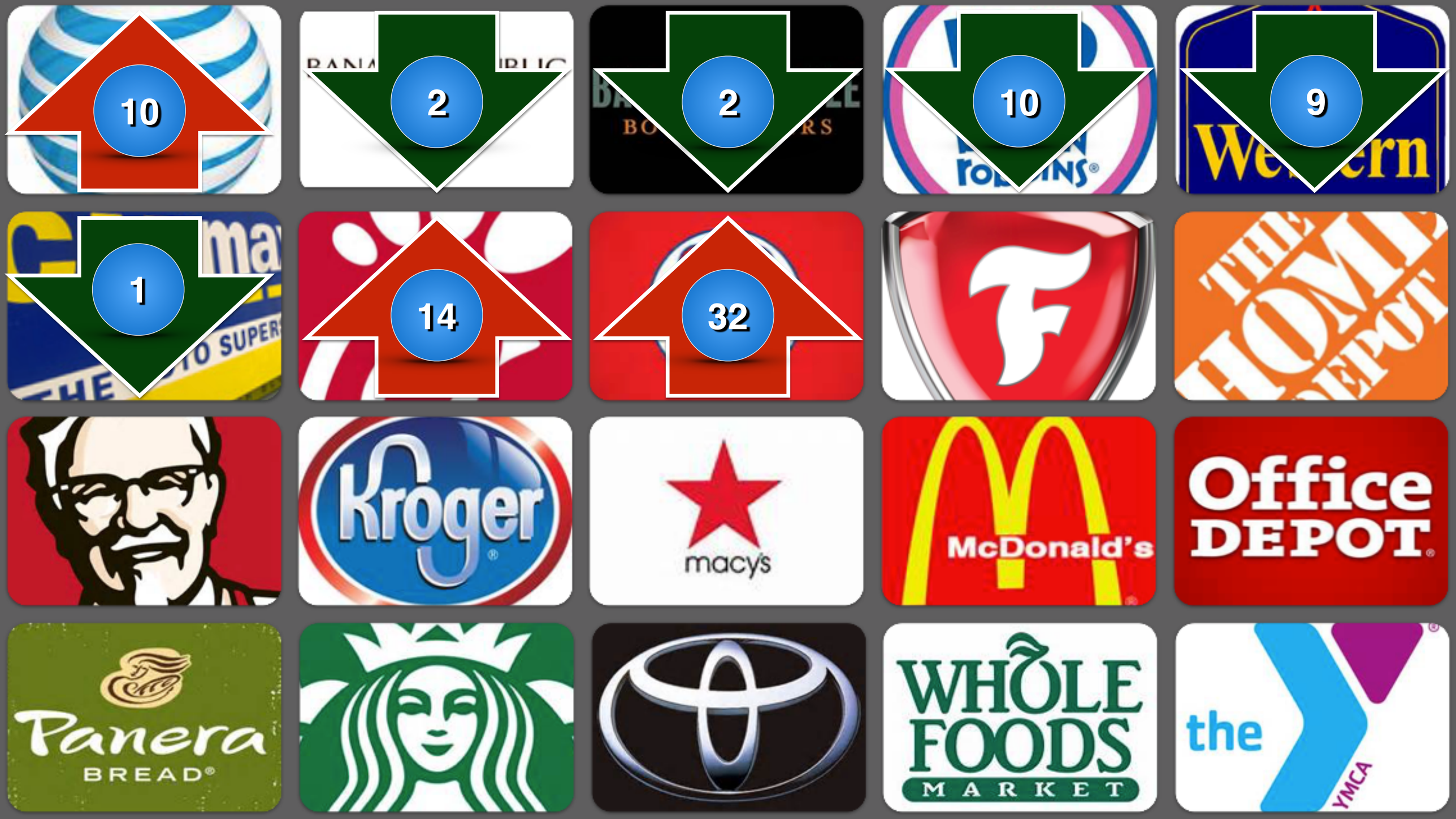

10
2
2
10
9
1
14
macys
McDonald's
Office DEPOT
Panera BREAD
WHOLE FOODS MARKET
the YMCA

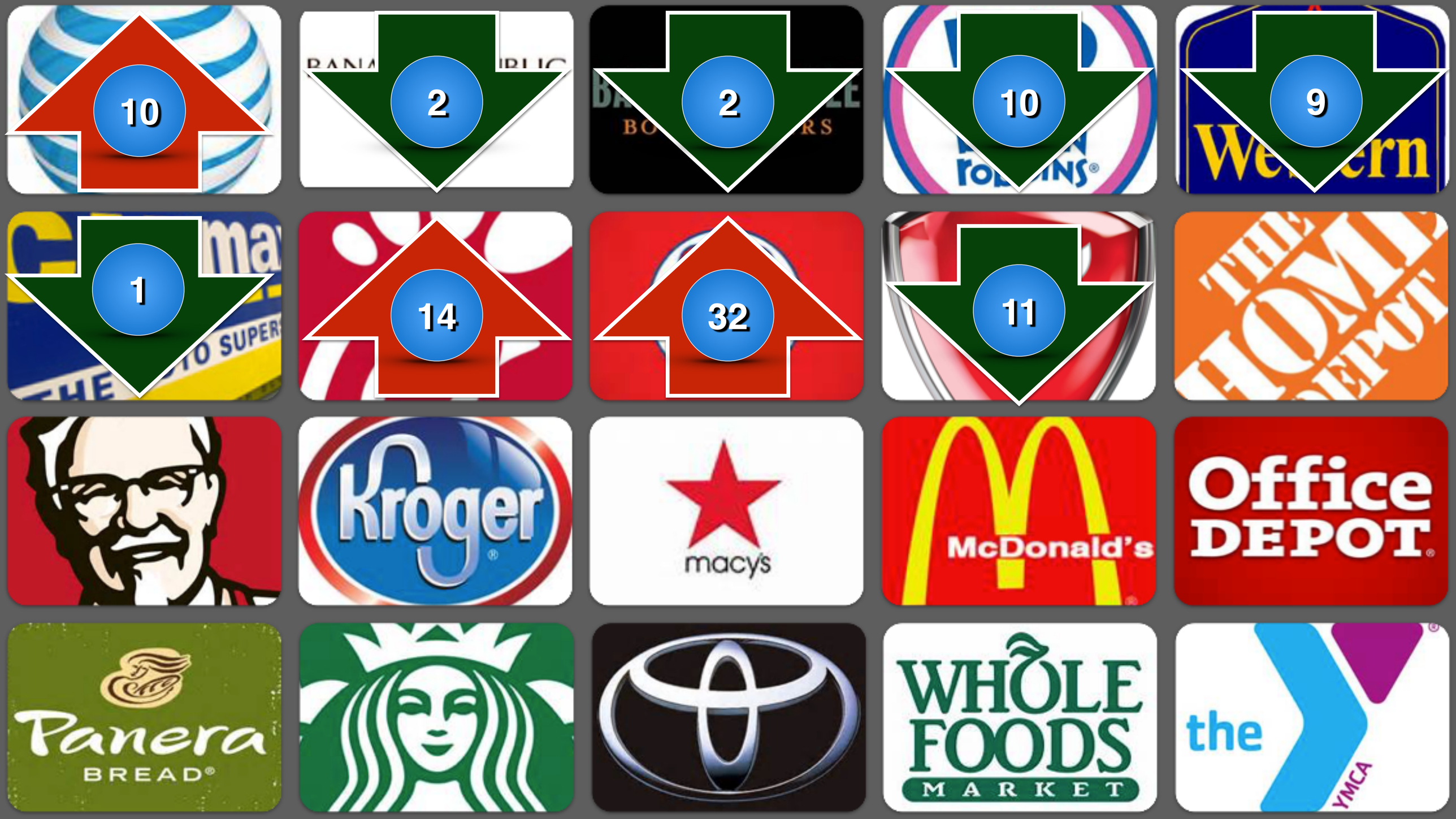

10
2
2
10
9
1
14
32
Kroger
macy's
McDonald's
Office DEPOT
Panera BREAD
WHOLE FOODS MARKET
the YMCA

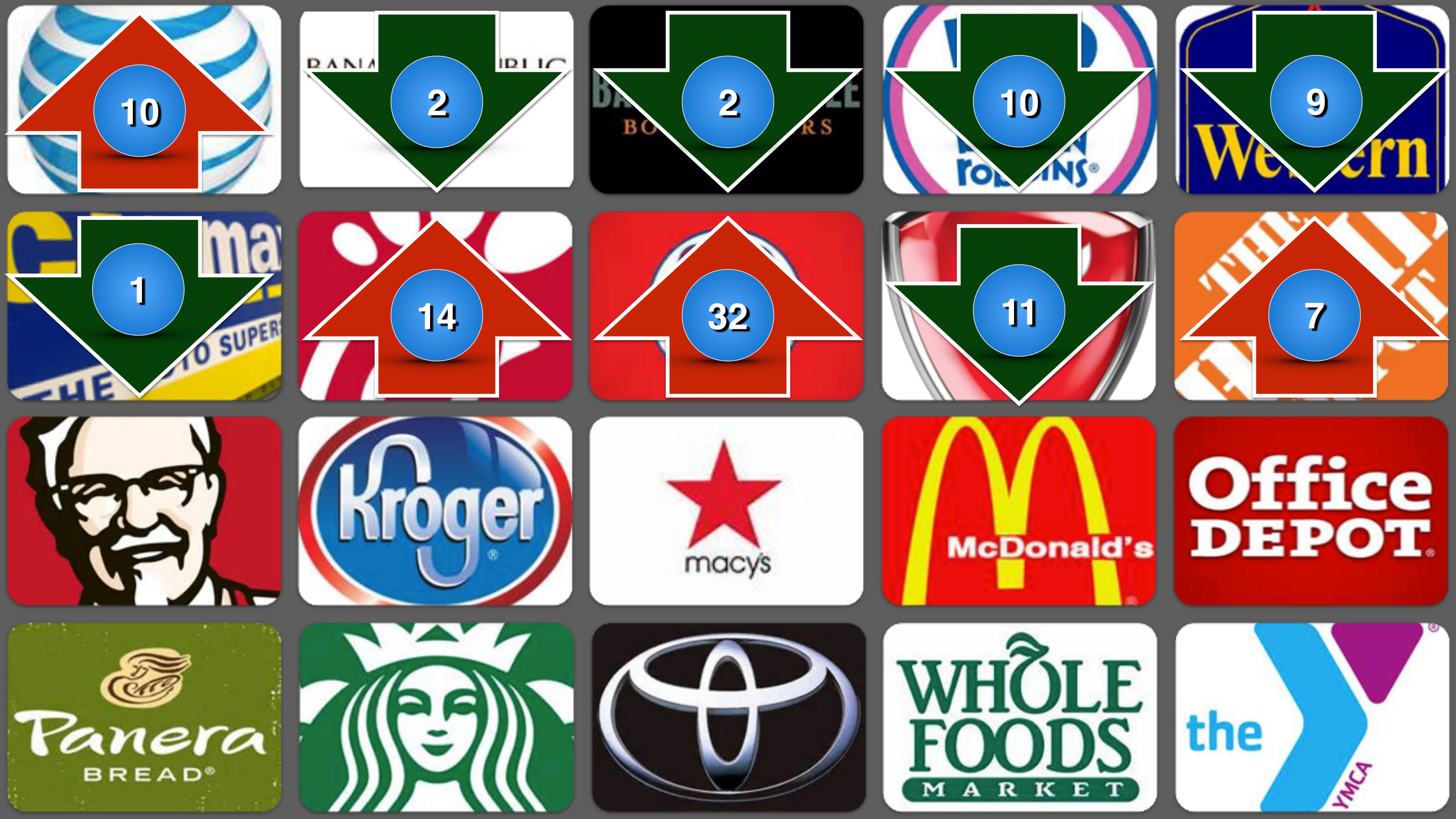

10
2
2
10
9
1
14
32
11
Kroger
macys
McDonald's
Office DEPOT
Panera BREAD
WHOLE FOODS MARKET
the YMCA

10
2
2

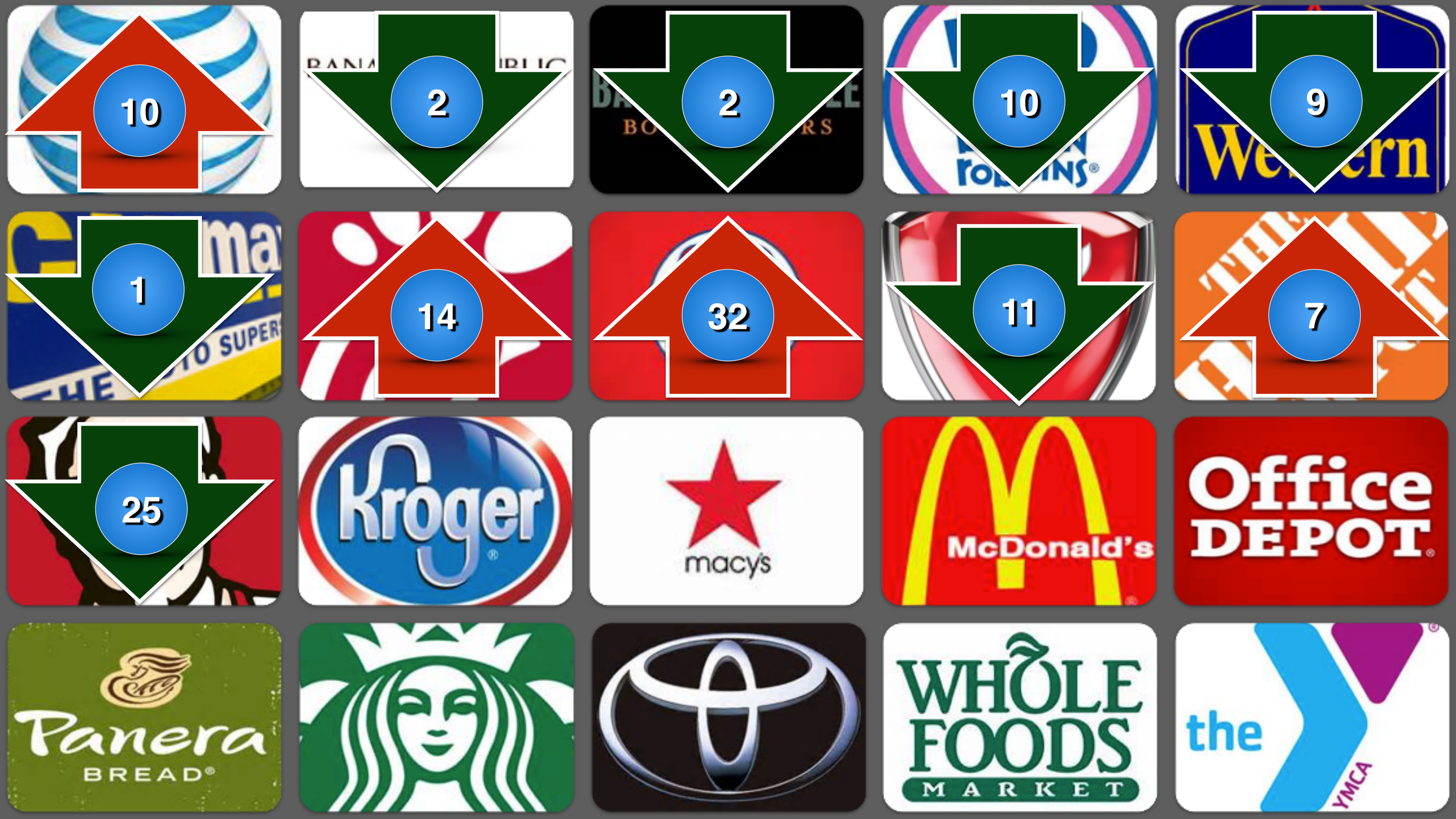

10
9
1
14
32
11
7
Kroger
macy's
McDonald's
Office DEPOT
Panera BREAD
WHOLE FOODS MARKET
the YMCA

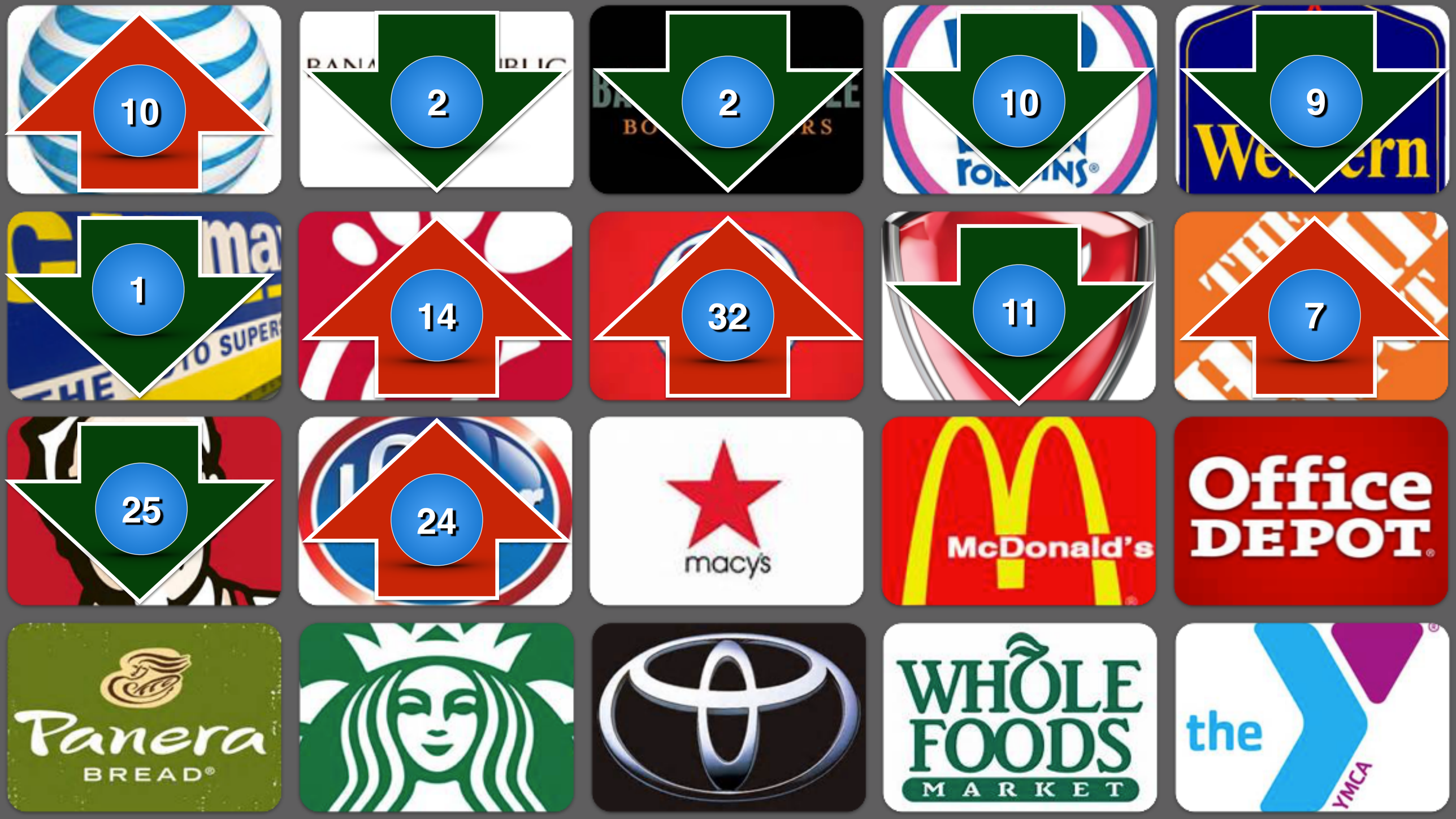

10
2
2
10
9
1
14
32
11
7
25
Kroger
macys
McDonald's
Office DEPOT
Panera BREAD
WHOLE FOODS MARKET
the YMCA

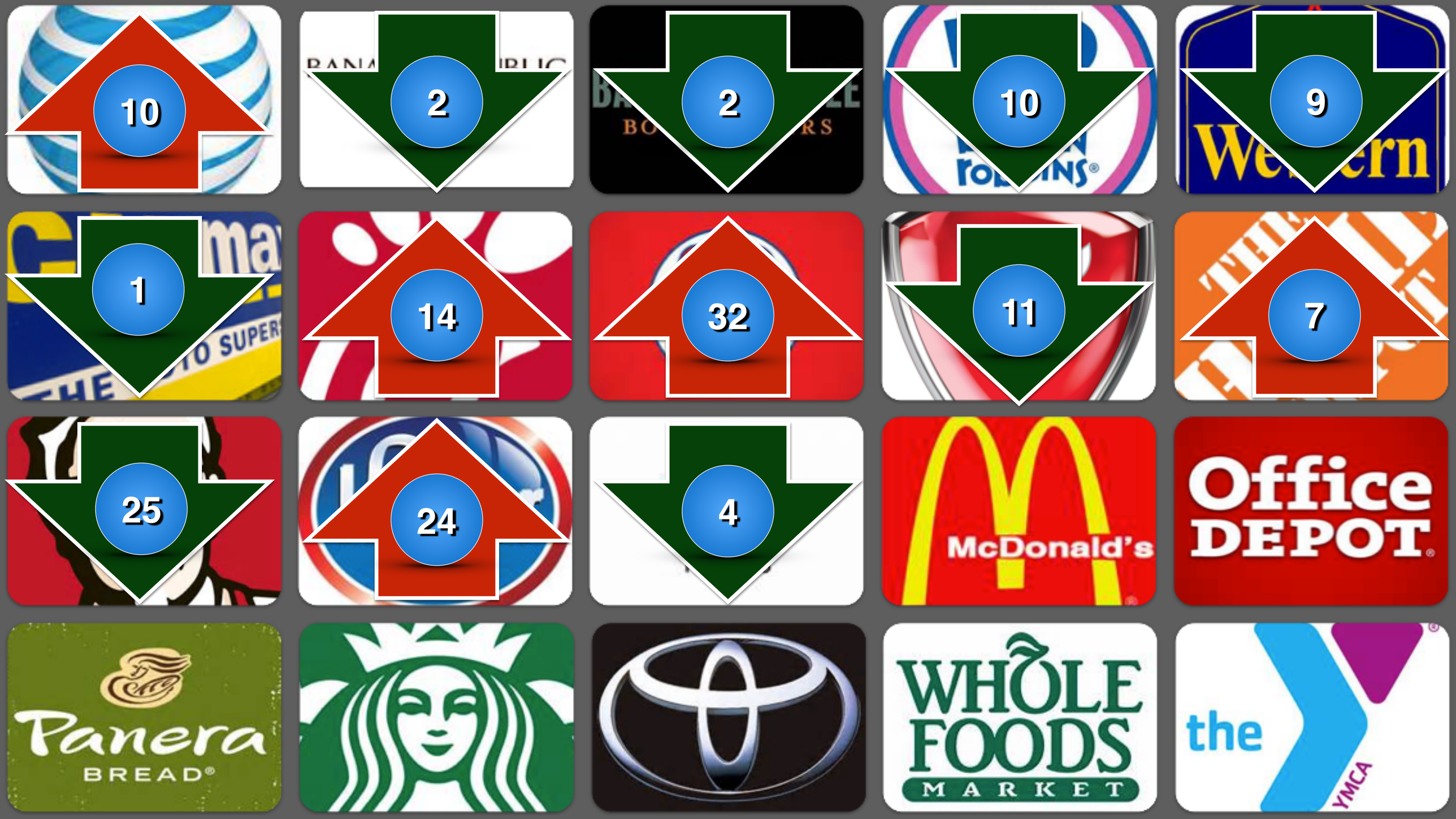

10
2
2
10
9
1
14
32
11
7
25
24
macys
McDonald's
Office DEPOT
Panera BREAD
WHOLE FOODS MARKET
the YMCA

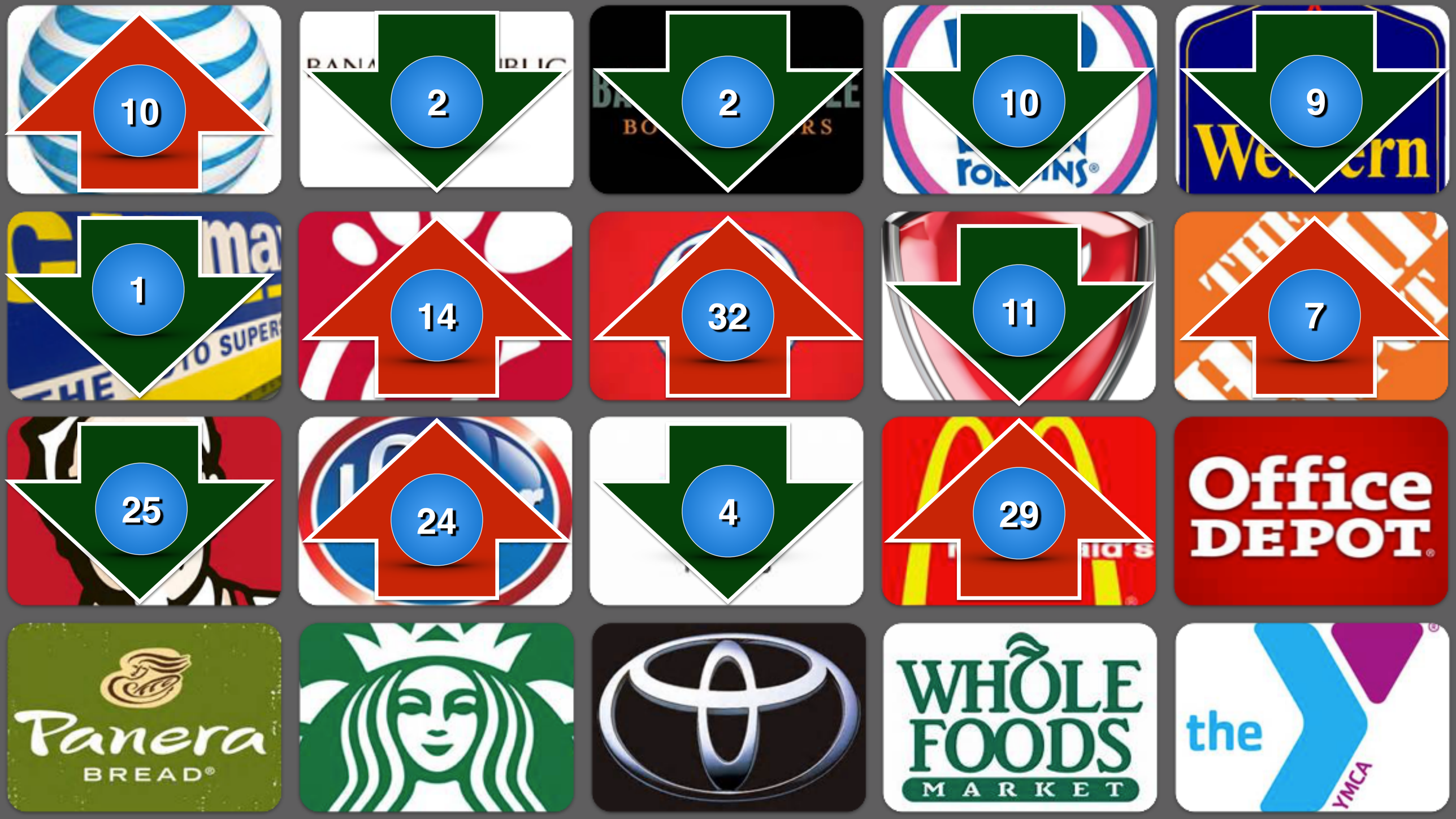

10
2
2
10
9
1
14
32
11
7
25
24
4
McDonald's
Office DEPOT
Panera BREAD
WHOLE FOODS MARKET
the YMCA

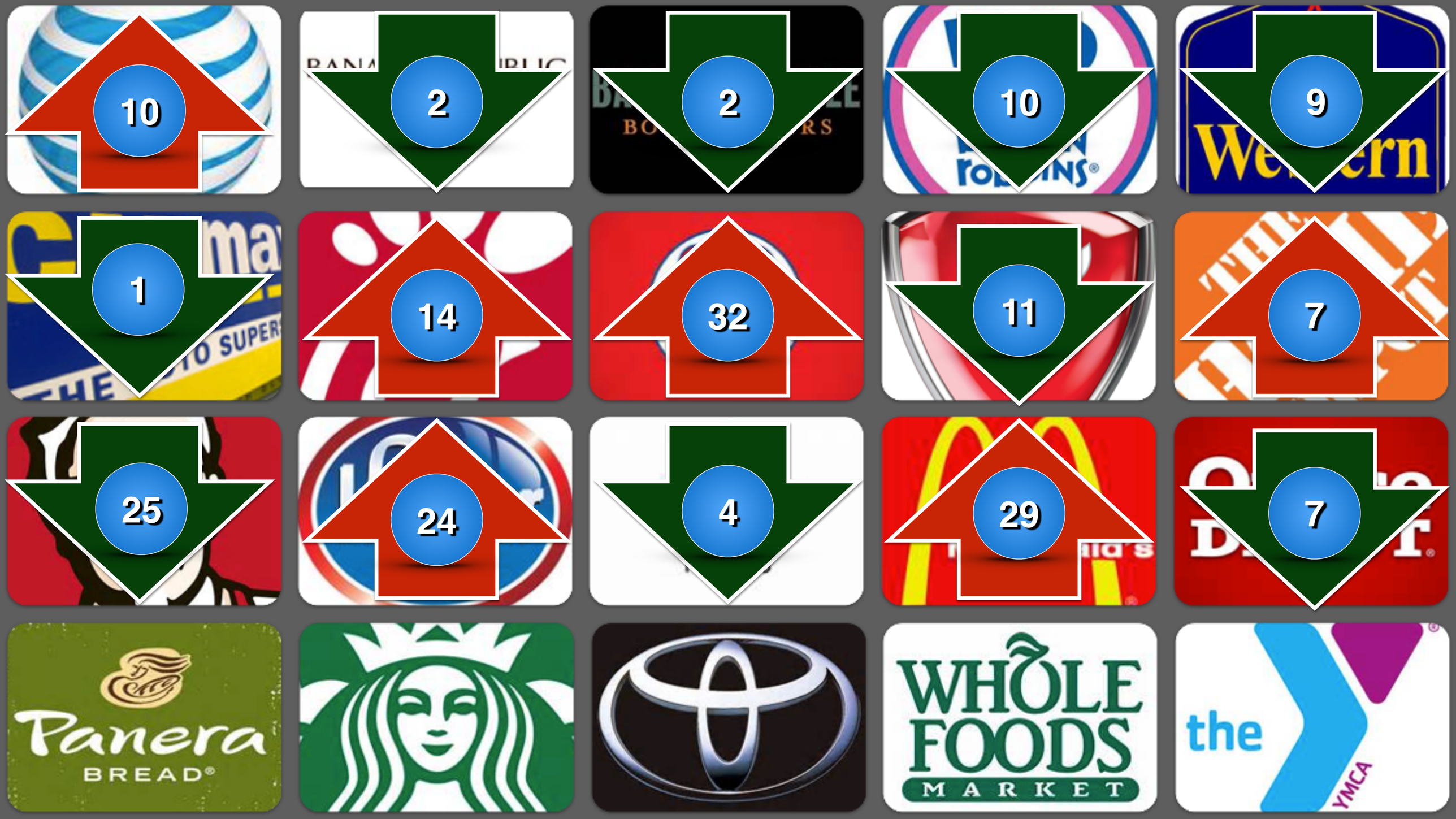

10
2
2
10
9
1
14
32
11
7
25
24
4
29
Office DEPOT
Panera BREAD
WHOLE FOODS MARKET
the YMCA

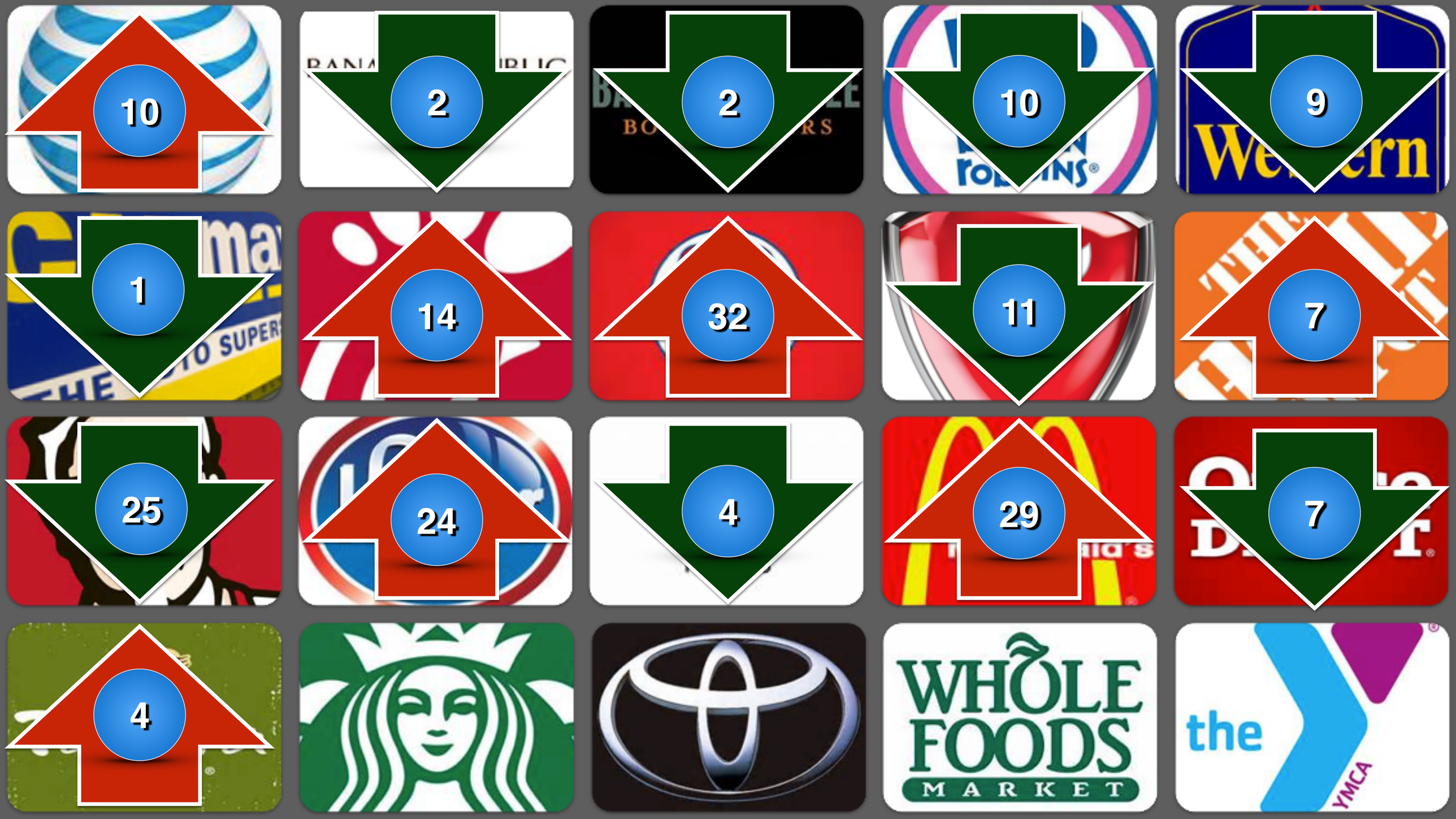

10
2
2
10
9
1
14
32
11
7
25
24
4
29
7
Panera
BREAD
WHOLE
FOODS
MARKET
the
YMCA

10
2
2
10

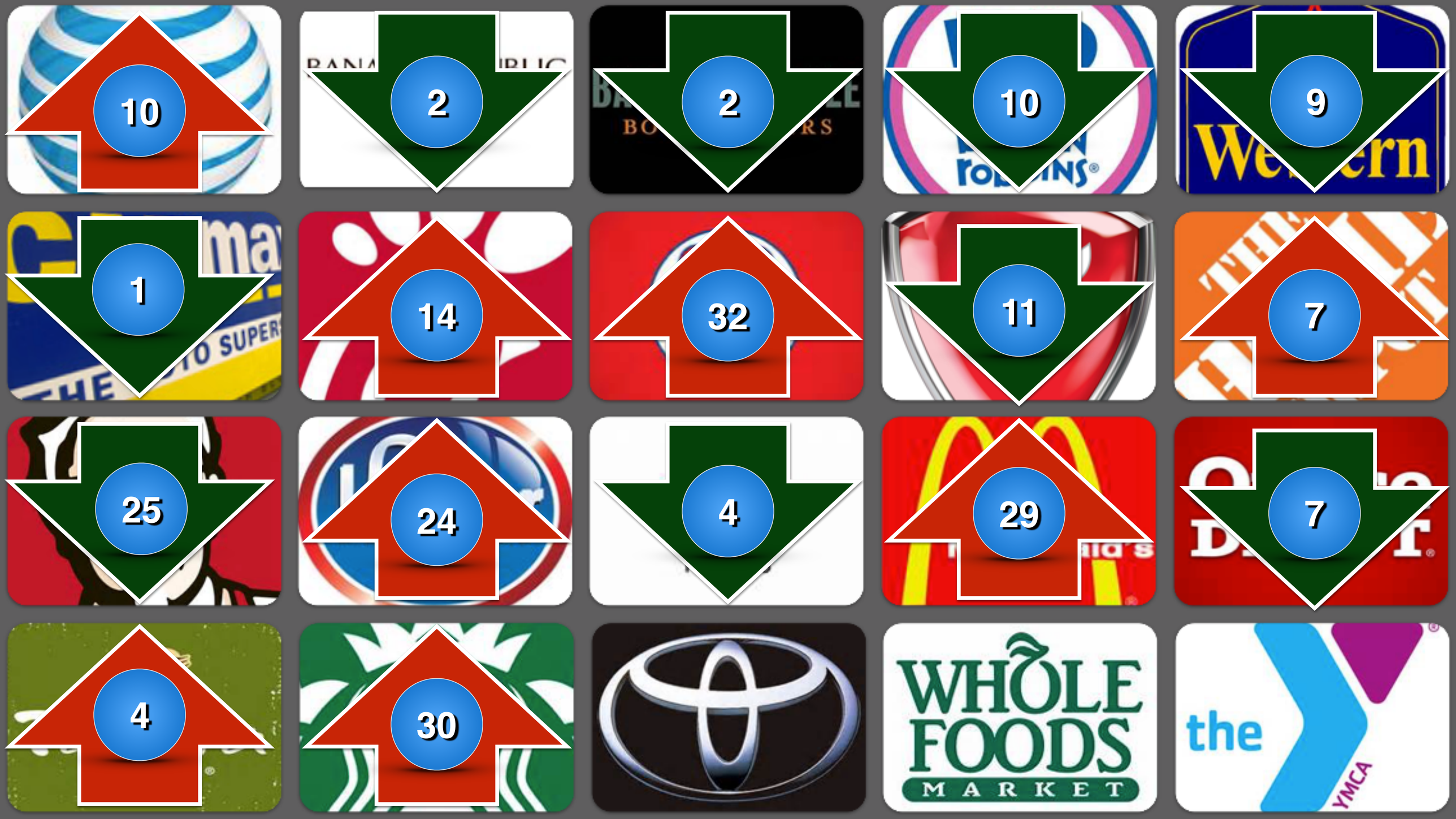

9
1
14
32
11
7
25
24
4
29
7
4
WHOLE FOODS MARKET
the YMCA

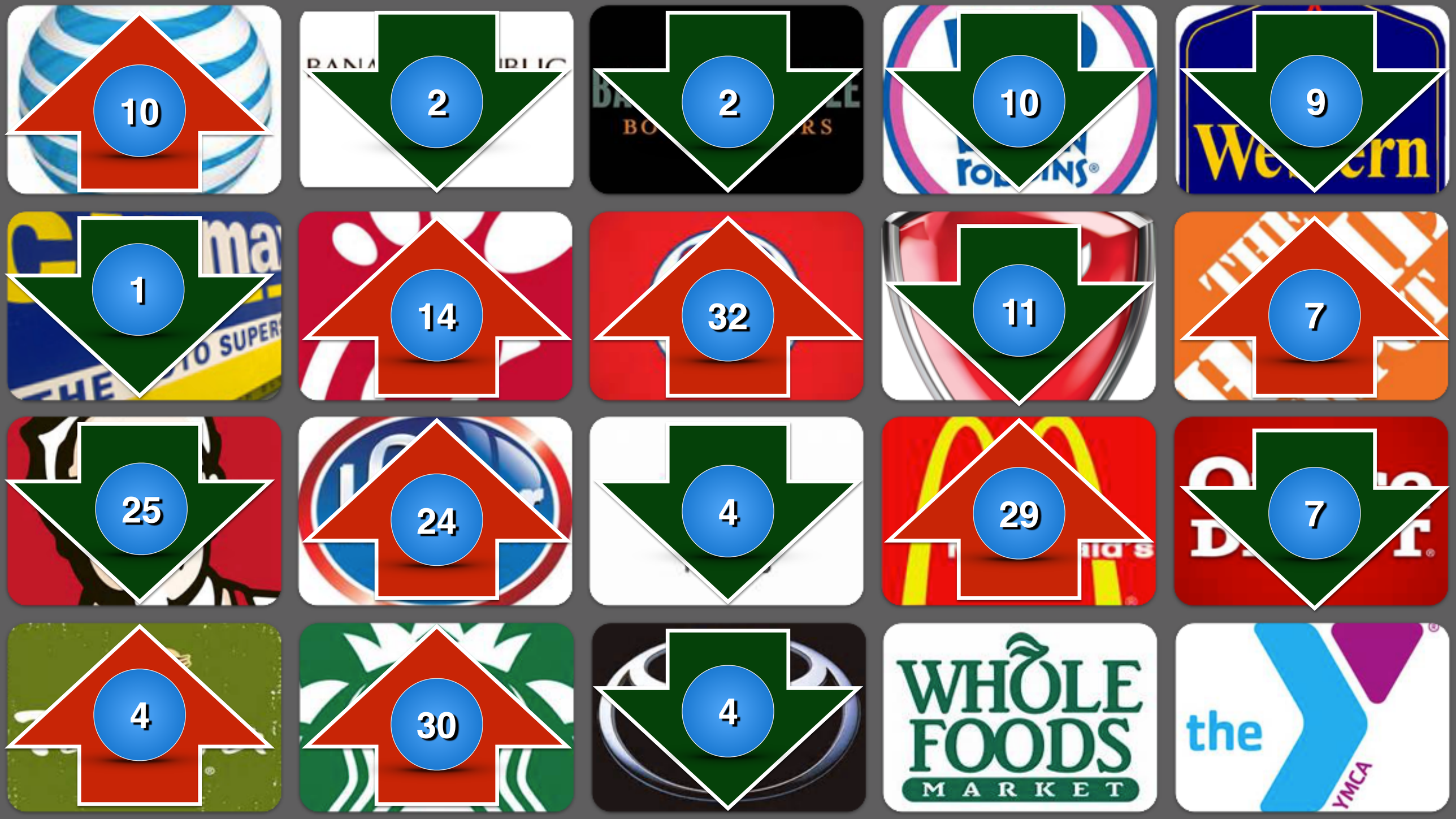

10
2
2
10
9
1
14
32
11
7
25
24
4
29
7
4
30
WHOLE FOODS MARKET
the YMCA

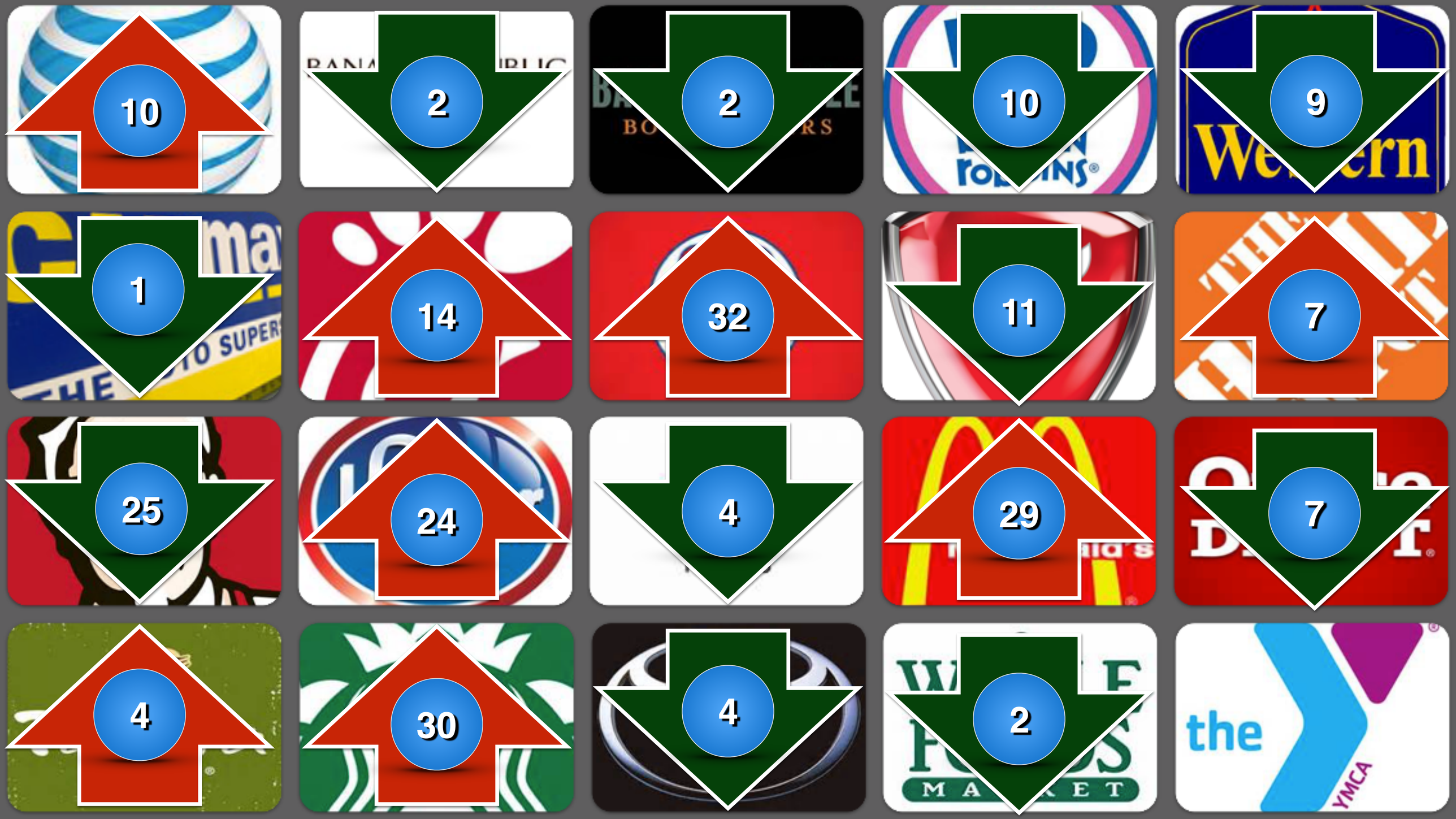

10
2
2
10
9
1
14
32
11
7
25
24
4
29
7
4
30
4
WHOLE FOODS MARKET
the YMCA

10
2
2
10
9
1
14
32
11
7
25
24
4
29
7
4
30
4
2

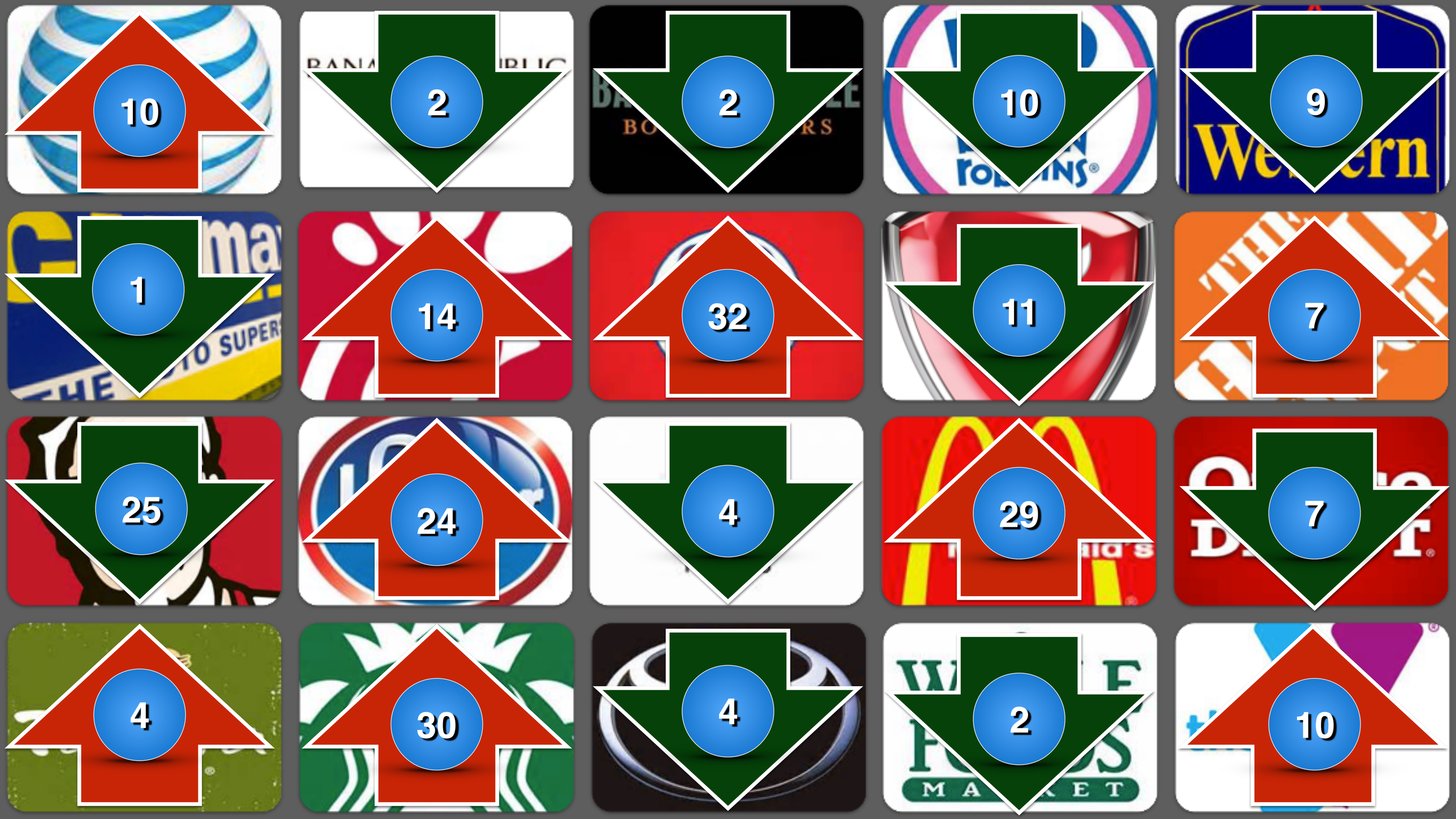
10
2
2
10
9
1
14
32
11
7
25
24
4
29
7
4
30
4
2
10

Will the correct # of each service actually be higher or lower than the # given?

Selected Services	Possible # of Services	Higher or Lower	Correct Answer	Explanation of Service Total Numbers What is the threshold and range for each specific service?
AT&T	**4**			
Banana Republic	**6**			
Barnes & Noble	**10**			
Baskin-Robbins	**22**			
Best Western	**15**			
CarMax	**5**			
Chick-Fil-A	**6**			
Circle K	**18**			
Firestone Auto Care	**22**			
Home Depot	**2**			
KFC	**35**			
Kroger	**12**			
Macy’s	**10**			
McDonald’s	**29**			
Office Depot	**12**			
Panera Bread	**4**			
Starbucks	**24**			
Toyota	**6**			
Whole Foods Market	**5**			
YMCA	**4**			

Will the correct # of each service actually be higher or lower than the # given?

Selected Services	Possible # of Services	Higher or Lower	Correct Answer	Explanation of Service Total Numbers What is the threshold and range for each specific service?
AT&T	4			
Banana Republic	6			
Barnes & Noble	10			
Baskin-Robbins	22			
Best Western	15			
CarMax	5			
Chick-Fil-A	6			
Circle K	18			
Firestone Auto Care	22			
Home Depot	2			
KFC	35			
Kroger	12			
Macy's	10			
McDonald's	29			
Office Depot	12			
Panera Bread	4			
Starbucks	24			
Toyota	6			
Whole Foods Market	5			
YMCA	4			

Will the correct # of each service actually be higher or lower than the # given?

Selected Services	Possible # of Services	Higher or Lower	Correct Answer	Explanation of Service Total Numbers What is the threshold and range for each specific service?
AT&T	4		10	
Banana Republic	6			
Barnes & Noble	10			
Baskin-Robbins	22			
Best Western	15			
CarMax	5			
Chick-Fil-A	6			
Circle K	18			
Firestone Auto Care	22			
Home Depot	2			
KFC	35			
Kroger	12			
Macy’s	10			
McDonald’s	29			
Office Depot	12			
Panera Bread	4			
Starbucks	24			
Toyota	6			
Whole Foods Market	5			
YMCA	4			

Will the correct # of each service actually be higher or lower than the # given?

Selected Services	Possible # of Services	Higher or Lower	Correct Answer	Explanation of Service Total Numbers What is the threshold and range for each specific service?
AT&T	4		10	
Banana Republic	6		2	
Barnes & Noble	10			
Baskin-Robbins	22			
Best Western	15			
CarMax	5			
Chick-Fil-A	6			
Circle K	18			
Firestone Auto Care	22			
Home Depot	2			
KFC	35			
Kroger	12			
Macy's	10			
McDonald's	29			
Office Depot	12			
Panera Bread	4			
Starbucks	24			
Toyota	6			
Whole Foods Market	5			
YMCA	4			

Will the correct # of each service actually be higher or lower than the # given?

Selected Services	Possible # of Services	Higher or Lower	Correct Answer	Explanation of Service Total Numbers What is the threshold and range for each specific service?
AT&T	4		10	
Banana Republic	6		2	
Barnes & Noble	10		2	
Baskin-Robbins	22			
Best Western	15			
CarMax	5			
Chick-Fil-A	6			
Circle K	18			
Firestone Auto Care	22			
Home Depot	2			
KFC	35			
Kroger	12			
Macy's	10			
McDonald's	29			
Office Depot	12			
Panera Bread	4			
Starbucks	24			
Toyota	6			
Whole Foods Market	5			
YMCA	4			

Will the correct # of each service actually be higher or lower than the # given?

Selected Services	Possible # of Services	Higher or Lower	Correct Answer	Explanation of Service Total Numbers What is the threshold and range for each specific service?
AT&T	4		10	
Banana Republic	6		2	
Barnes & Noble	10		2	
Baskin-Robbins	22		10	
Best Western	15			
CarMax	5			
Chick-Fil-A	6			
Circle K	18			
Firestone Auto Care	22			
Home Depot	2			
KFC	35			
Kroger	12			
Macy's	10			
McDonald's	29			
Office Depot	12			
Panera Bread	4			
Starbucks	24			
Toyota	6			
Whole Foods Market	5			
YMCA	4			

Will the correct # of each service actually be higher or lower than the # given?

Selected Services	Possible # of Services	Higher or Lower	Correct Answer	Explanation of Service Total Numbers What is the threshold and range for each specific service?
AT&T	4		10	
Banana Republic	6		2	
Barnes & Noble	10		2	
Baskin-Robbins	22		10	
Best Western	15		9	
CarMax	5			
Chick-Fil-A	6			
Circle K	18			
Firestone Auto Care	22			
Home Depot	2			
KFC	35			
Kroger	12			
Macy's	10			
McDonald's	29			
Office Depot	12			
Panera Bread	4			
Starbucks	24			
Toyota	6			
Whole Foods Market	5			
YMCA	4			

Will the correct # of each service actually be higher or lower than the # given?

Selected Services	Possible # of Services	Higher or Lower	Correct Answer	Explanation of Service Total Numbers What is the threshold and range for each specific service?
AT&T	4		10	
Banana Republic	6		2	
Barnes & Noble	10		2	
Baskin-Robbins	22		10	
Best Western	15		9	
CarMax	5		1	
Chick-Fil-A	6			
Circle K	18			
Firestone Auto Care	22			
Home Depot	2			
KFC	35			
Kroger	12			
Macy's	10			
McDonald's	29			
Office Depot	12			
Panera Bread	4			
Starbucks	24			
Toyota	6			
Whole Foods Market	5			
YMCA	4			

Will the correct # of each service actually be higher or lower than the # given?

Selected Services	Possible # of Services	Higher or Lower	Correct Answer	Explanation of Service Total Numbers What is the threshold and range for each specific service?
AT&T	4		10	
Banana Republic	6		2	
Barnes & Noble	10		2	
Baskin-Robbins	22		10	
Best Western	15		9	
CarMax	5		1	
Chick-Fil-A	6		14	
Circle K	18			
Firestone Auto Care	22			
Home Depot	2			
KFC	35			
Kroger	12			
Macy's	10			
McDonald's	29			
Office Depot	12			
Panera Bread	4			
Starbucks	24			
Toyota	6			
Whole Foods Market	5			
YMCA	4			

Will the correct # of each service actually be higher or lower than the # given?

Selected Services	Possible # of Services	Higher or Lower	Correct Answer	Explanation of Service Total Numbers What is the threshold and range for each specific service?
AT&T	4		10	
Banana Republic	6		2	
Barnes & Noble	10		2	
Baskin-Robbins	22		10	
Best Western	15		9	
CarMax	5		1	
Chick-Fil-A	6		14	
Circle K	18		32	
Firestone Auto Care	22			
Home Depot	2			
KFC	35			
Kroger	12			
Macy's	10			
McDonald's	29			
Office Depot	12			
Panera Bread	4			
Starbucks	24			
Toyota	6			
Whole Foods Market	5			
YMCA	4			

Will the correct # of each service actually be higher or lower than the # given?

Selected Services	Possible # of Services	Higher or Lower	Correct Answer	Explanation of Service Total Numbers What is the threshold and range for each specific service?
AT&T	4		10	
Banana Republic	6		2	
Barnes & Noble	10		2	
Baskin-Robbins	22		10	
Best Western	15		9	
CarMax	5		1	
Chick-Fil-A	6		14	
Circle K	18		32	
Firestone Auto Care	22		11	
Home Depot	2			
KFC	35			
Kroger	12			
Macy's	10			
McDonald's	29			
Office Depot	12			
Panera Bread	4			
Starbucks	24			
Toyota	6			
Whole Foods Market	5			
YMCA	4			

Will the correct # of each service actually be higher or lower than the # given?

Selected Services	Possible # of Services	Higher or Lower	Correct Answer	Explanation of Service Total Numbers What is the threshold and range for each specific service?
AT&T	4		10	
Banana Republic	6		2	
Barnes & Noble	10		2	
Baskin-Robbins	22		10	
Best Western	15		9	
CarMax	5		1	
Chick-Fil-A	6		14	
Circle K	18		32	
Firestone Auto Care	22		11	
Home Depot	2		7	
KFC	35			
Kroger	12			
Macy's	10			
McDonald's	29			
Office Depot	12			
Panera Bread	4			
Starbucks	24			
Toyota	6			
Whole Foods Market	5			
YMCA	4			

Will the correct # of each service actually be higher or lower than the # given?

Selected Services	Possible # of Services	Higher or Lower	Correct Answer	Explanation of Service Total Numbers What is the threshold and range for each specific service?
AT&T	4		10	
Banana Republic	6		2	
Barnes & Noble	10		2	
Baskin-Robbins	22		10	
Best Western	15		9	
CarMax	5		1	
Chick-Fil-A	6		14	
Circle K	18		32	
Firestone Auto Care	22		11	
Home Depot	2		7	
KFC	35		25	
Kroger	12			
Macy's	10			
McDonald's	29			
Office Depot	12			
Panera Bread	4			
Starbucks	24			
Toyota	6			
Whole Foods Market	5			
YMCA	4			

Will the correct # of each service actually be higher or lower than the # given?

Selected Services	Possible # of Services	Higher or Lower	Correct Answer	Explanation of Service Total Numbers What is the threshold and range for each specific service?
AT&T	4		10	
Banana Republic	6		2	
Barnes & Noble	10		2	
Baskin-Robbins	22		10	
Best Western	15		9	
CarMax	5		1	
Chick-Fil-A	6		14	
Circle K	18		32	
Firestone Auto Care	22		11	
Home Depot	2		7	
KFC	35		25	
Kroger	12		24	
Macy's	10			
McDonald's	29			
Office Depot	12			
Panera Bread	4			
Starbucks	24			
Toyota	6			
Whole Foods Market	5			
YMCA	4			

Will the correct # of each service actually be higher or lower than the # given?

Selected Services	Possible # of Services	Higher or Lower	Correct Answer	Explanation of Service Total Numbers What is the threshold and range for each specific service?
AT&T	4		10	
Banana Republic	6		2	
Barnes & Noble	10		2	
Baskin-Robbins	22		10	
Best Western	15		9	
CarMax	5		1	
Chick-Fil-A	6		14	
Circle K	18		32	
Firestone Auto Care	22		11	
Home Depot	2		7	
KFC	35		25	
Kroger	12		24	
Macy's	10		4	
McDonald's	29			
Office Depot	12			
Panera Bread	4			
Starbucks	24			
Toyota	6			
Whole Foods Market	5			
YMCA	4			

Will the correct # of each service actually be higher or lower than the # given?

Selected Services	Possible # of Services	Higher or Lower	Correct Answer	Explanation of Service Total Numbers What is the threshold and range for each specific service?
AT&T	4		10	
Banana Republic	6		2	
Barnes & Noble	10		2	
Baskin-Robbins	22		10	
Best Western	15		9	
CarMax	5		1	
Chick-Fil-A	6		14	
Circle K	18		32	
Firestone Auto Care	22		11	
Home Depot	2		7	
KFC	35		25	
Kroger	12		24	
Macy's	10		4	
McDonald's	29		37	
Office Depot	12			
Panera Bread	4			
Starbucks	24			
Toyota	6			
Whole Foods Market	5			
YMCA	4			

Will the correct # of each service actually be higher or lower than the # given?

Selected Services	Possible # of Services	Higher or Lower	Correct Answer	Explanation of Service Total Numbers What is the threshold and range for each specific service?
AT&T	4		10	
Banana Republic	6		2	
Barnes & Noble	10		2	
Baskin-Robbins	22		10	
Best Western	15		9	
CarMax	5		1	
Chick-Fil-A	6		14	
Circle K	18		32	
Firestone Auto Care	22		11	
Home Depot	2		7	
KFC	35		25	
Kroger	12		24	
Macy's	10		4	
McDonald's	29		37	
Office Depot	12		7	
Panera Bread	4			
Starbucks	24			
Toyota	6			
Whole Foods Market	5			
YMCA	4			

Will the correct # of each service actually be higher or lower than the # given?

Selected Services	Possible # of Services	Higher or Lower	Correct Answer	Explanation of Service Total Numbers What is the threshold and range for each specific service?
AT&T	4		10	
Banana Republic	6		2	
Barnes & Noble	10		2	
Baskin-Robbins	22		10	
Best Western	15		9	
CarMax	5		1	
Chick-Fil-A	6		14	
Circle K	18		32	
Firestone Auto Care	22		11	
Home Depot	2		7	
KFC	35		25	
Kroger	12		24	
Macy's	10		4	
McDonald's	29		37	
Office Depot	12		7	
Panera Bread	4		8	
Starbucks	24			
Toyota	6			
Whole Foods Market	5			
YMCA	4			

Will the correct # of each service actually be higher or lower than the # given?

Selected Services	Possible # of Services	Higher or Lower	Correct Answer	Explanation of Service Total Numbers What is the threshold and range for each specific service?
AT&T	4		10	
Banana Republic	6		2	
Barnes & Noble	10		2	
Baskin-Robbins	22		10	
Best Western	15		9	
CarMax	5		1	
Chick-Fil-A	6		14	
Circle K	18		32	
Firestone Auto Care	22		11	
Home Depot	2		7	
KFC	35		25	
Kroger	12		24	
Macy's	10		4	
McDonald's	29		37	
Office Depot	12		7	
Panera Bread	4		8	
Starbucks	24		30	
Toyota	6			
Whole Foods Market	5			
YMCA	4			

Will the correct # of each service actually be higher or lower than the # given?

Selected Services	Possible # of Services	Higher or Lower	Correct Answer	Explanation of Service Total Numbers What is the threshold and range for each specific service?
AT&T	4		10	
Banana Republic	6		2	
Barnes & Noble	10		2	
Baskin-Robbins	22		10	
Best Western	15		9	
CarMax	5		1	
Chick-Fil-A	6		14	
Circle K	18		32	
Firestone Auto Care	22		11	
Home Depot	2		7	
KFC	35		25	
Kroger	12		24	
Macy's	10		4	
McDonald's	29		37	
Office Depot	12		7	
Panera Bread	4		8	
Starbucks	24		30	
Toyota	6		4	
Whole Foods Market	5			
YMCA	4			

Will the correct # of each service actually be higher or lower than the # given?

Selected Services	Possible # of Services	Higher or Lower	Correct Answer	Explanation of Service Total Numbers What is the threshold and range for each specific service?
AT&T	4		10	
Banana Republic	6		2	
Barnes & Noble	10		2	
Baskin-Robbins	22		10	
Best Western	15		9	
CarMax	5		1	
Chick-Fil-A	6		14	
Circle K	18		32	
Firestone Auto Care	22		11	
Home Depot	2		7	
KFC	35		25	
Kroger	12		24	
Macy's	10		4	
McDonald's	29		37	
Office Depot	12		7	
Panera Bread	4		8	
Starbucks	24		30	
Toyota	6		4	
Whole Foods Market	5		2	
YMCA	4			

Will the correct # of each service actually be higher or lower than the # given?

Selected Services	Possible # of Services	Higher or Lower	Correct Answer	Explanation of Service Total Numbers What is the threshold and range for each specific service?
AT&T	4		10	
Banana Republic	6		2	
Barnes & Noble	10		2	
Baskin-Robbins	22		10	
Best Western	15		9	
CarMax	5		1	
Chick-Fil-A	6		14	
Circle K	18		32	
Firestone Auto Care	22		11	
Home Depot	2		7	
KFC	35		25	
Kroger	12		24	
Macy's	10		4	
McDonald's	29		37	
Office Depot	12		7	
Panera Bread	4		8	
Starbucks	24		30	
Toyota	6		4	
Whole Foods Market	5		2	
YMCA	4		10	